Tell the Time: Writing the Time

Underneath each clock, write the time shown.

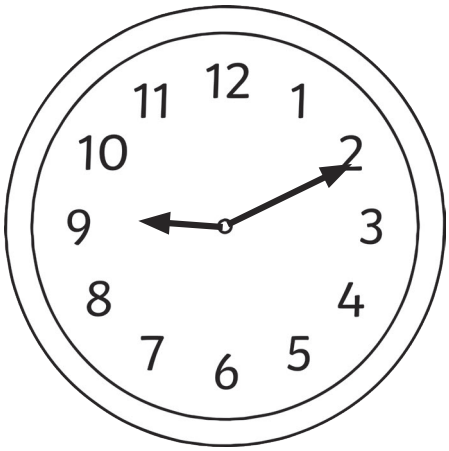

_____ minutes past _____

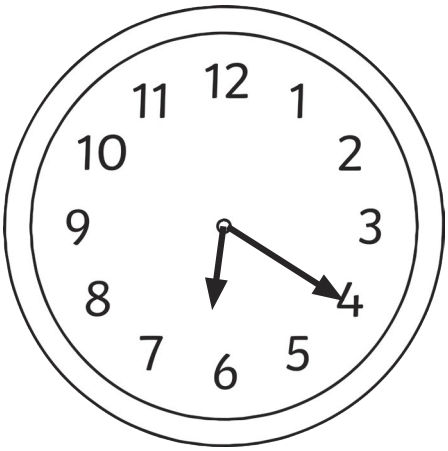

_____ minutes past _____

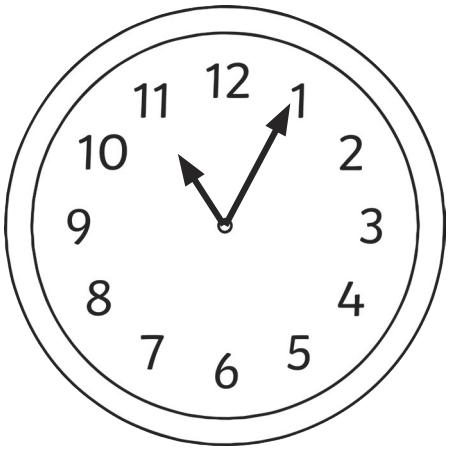

_____ minutes past _____

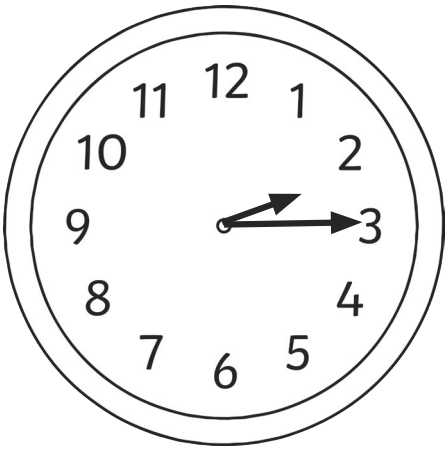

_____ minutes past _____

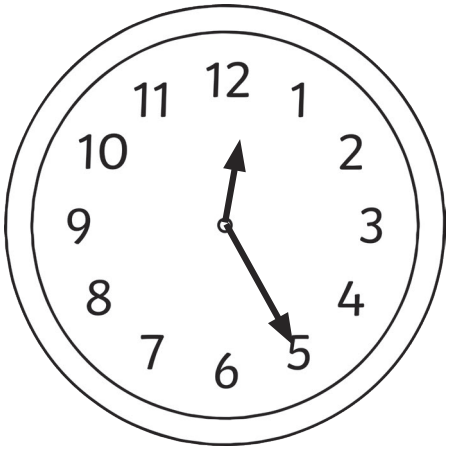

_____ minutes past _____

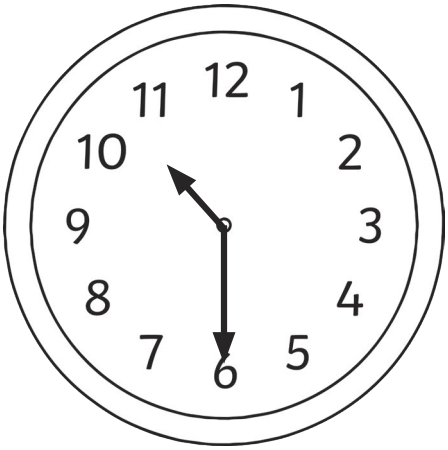

_____ minutes past _____

Tell the Time: Writing the Time

Underneath each clock, write the time shown.

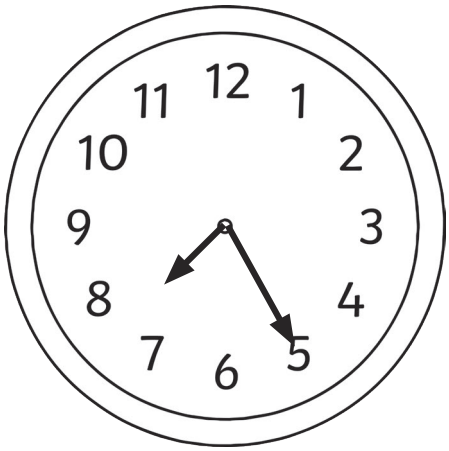

_____ minutes past _____

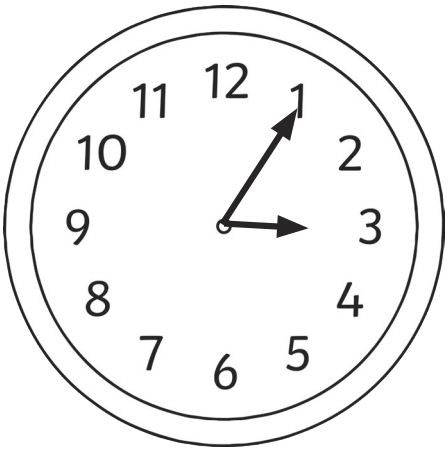

_____ minutes past _____

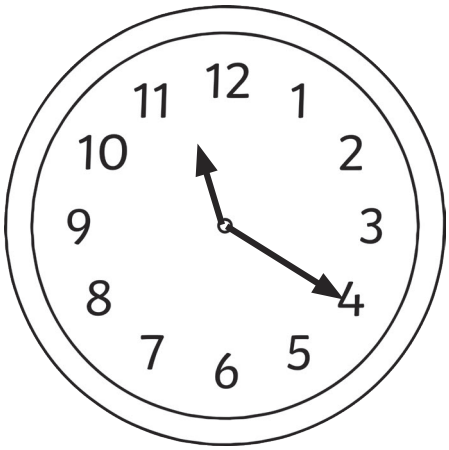

_____ minutes past _____

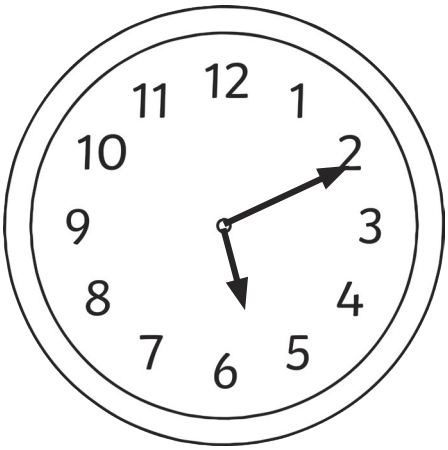

_____ minutes past _____

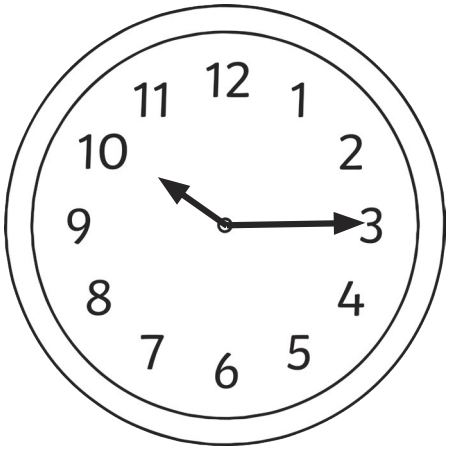

_____ minutes past _____

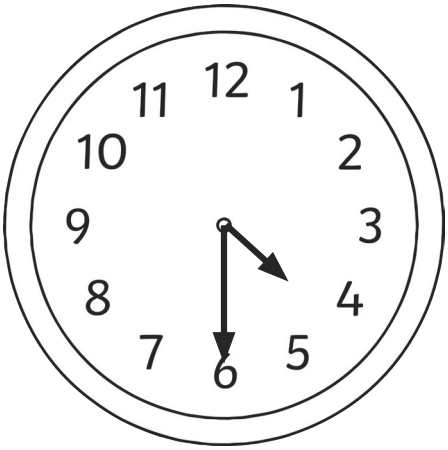

_____ minutes past _____

Tell the Time: Writing the Time

Use a ruler to draw hands on the clock faces to show these times.

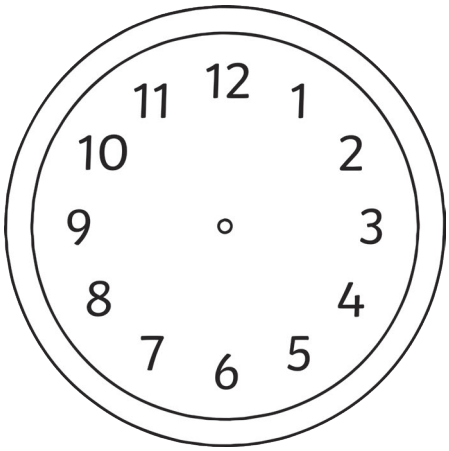

Five minutes past seven.

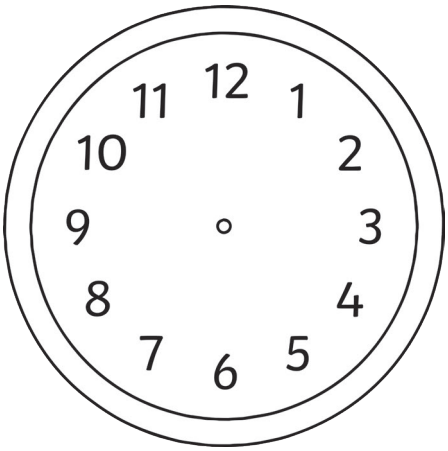

Quarter past six.

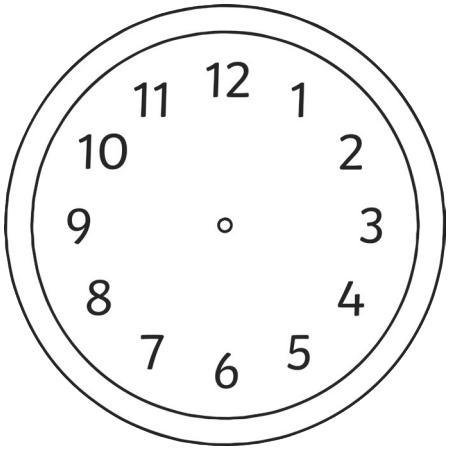

Twenty minutes past ten.

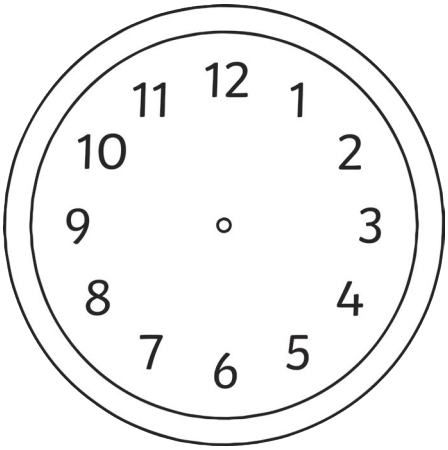

Ten minutes past four.

Tell the Time: Writing the Time

Underneath each clock, write the time shown.

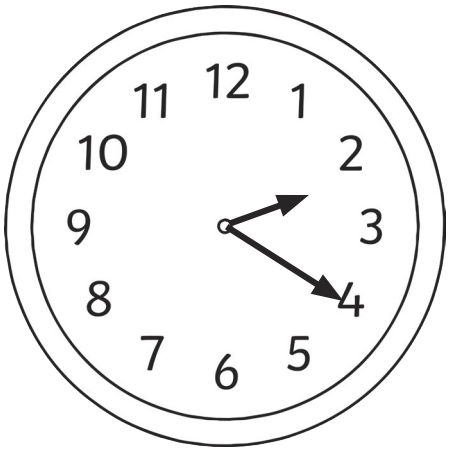

_____ minutes past _____

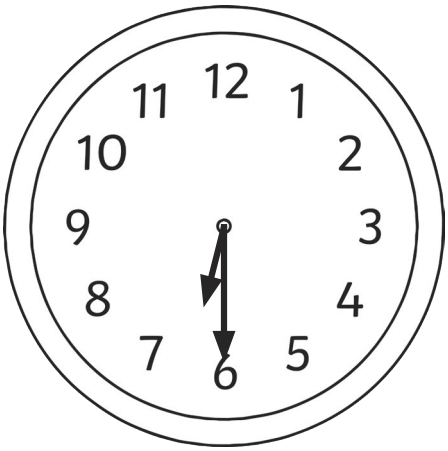

_____ minutes past _____

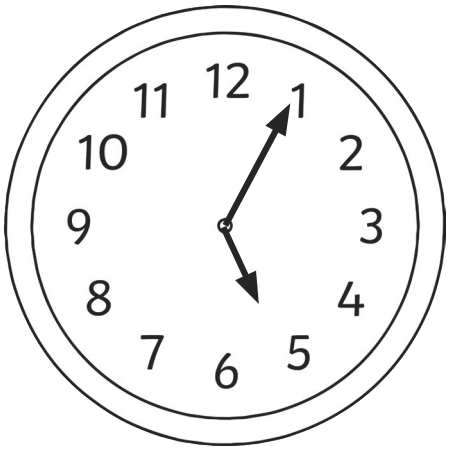

_____ minutes past _____

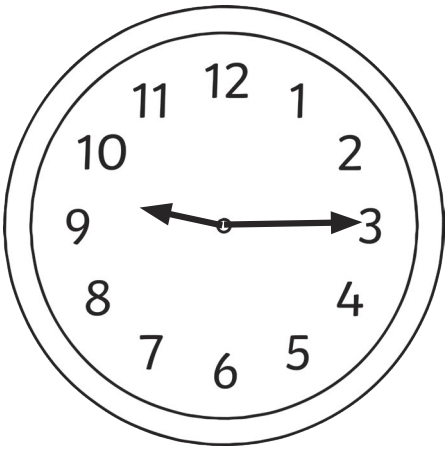

_____ minutes past _____

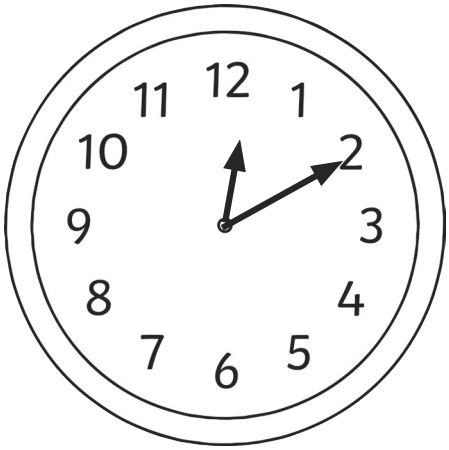

_____ minutes past _____

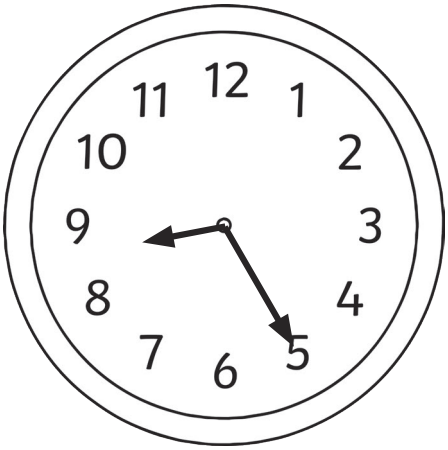

_____ minutes past _____

Tell the Time: Writing the Time

Use a ruler to draw hands on the clock faces to show these times.

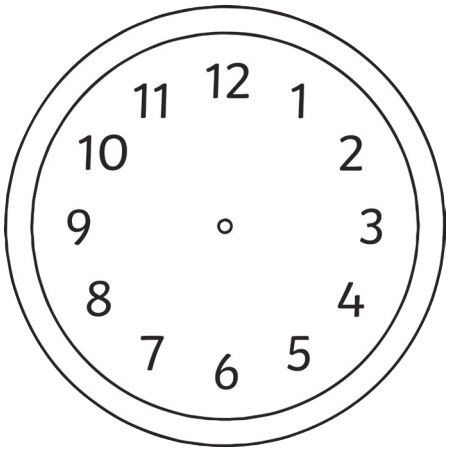

Half past nine.

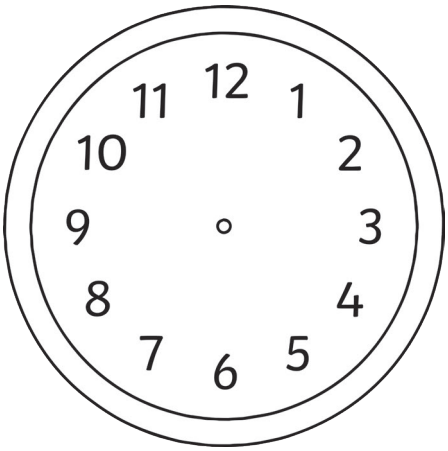

Five minutes past eleven.

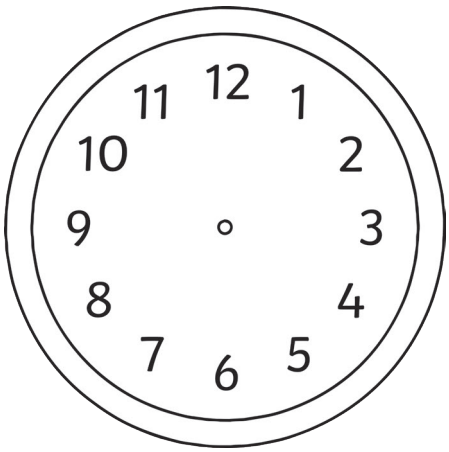

Twenty-five minutes past two.

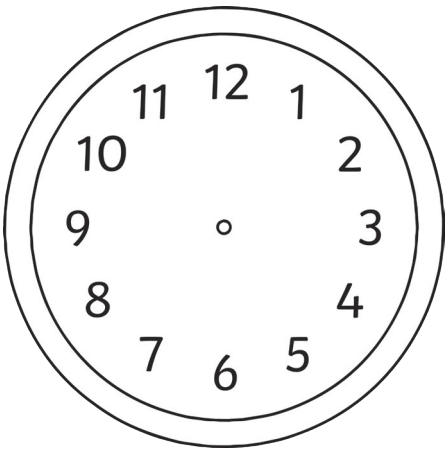

Twenty minutes past eight.

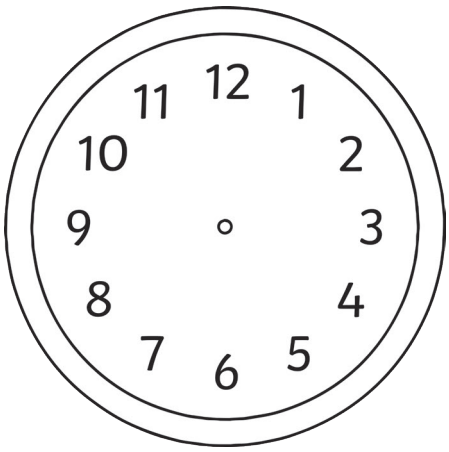

Quarter past six.

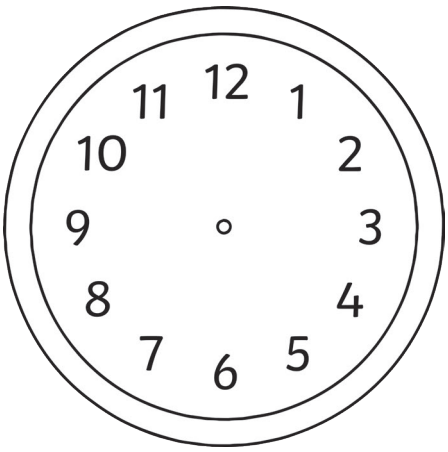

Ten minutes past ten.

Tell the Time: Answers

Underneath each clock, write the time shown.

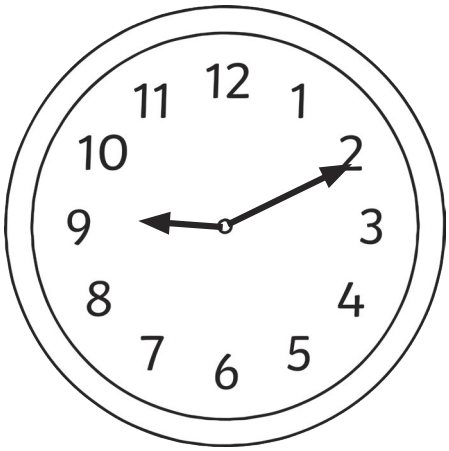

Ten minutes past nine.

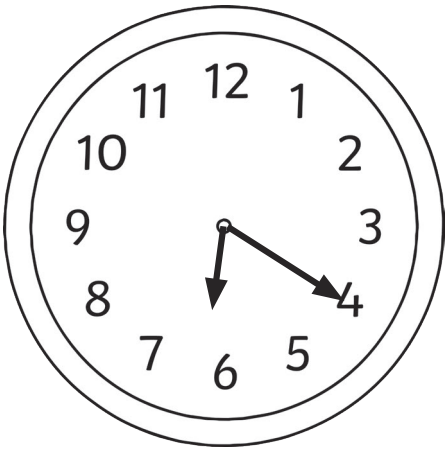

Twenty minutes past six.

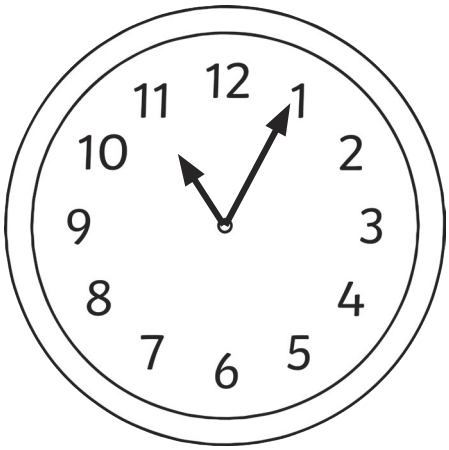

Five minutes past eleven.

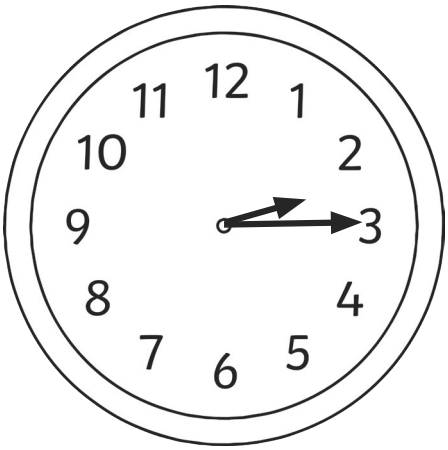

Quarter past two.

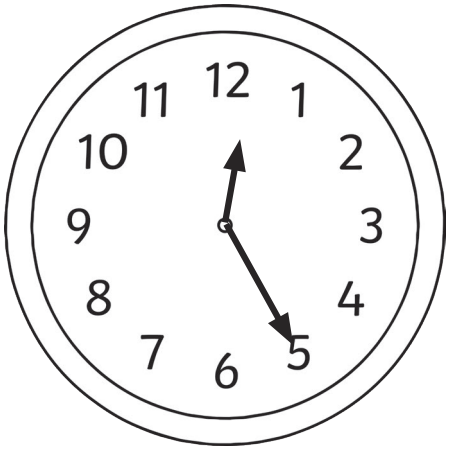

Twenty-five minutes past twelve.

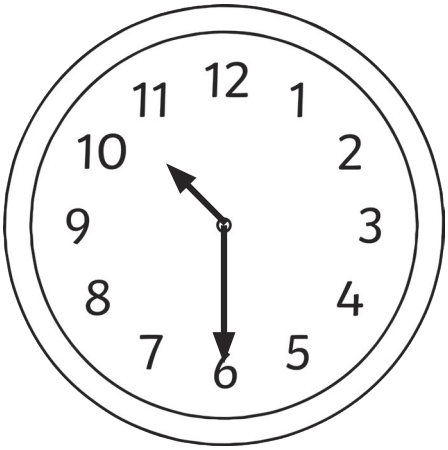

Half past ten.

Tell the Time: Answers

Underneath each clock, write the time shown.

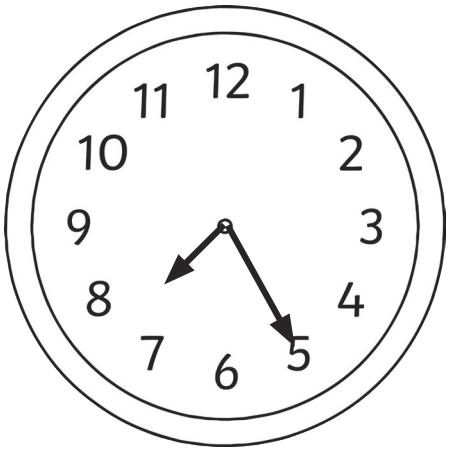

Twenty-five minutes past seven.

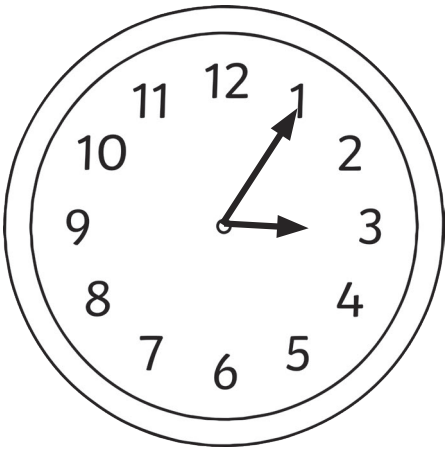

Five minutes past three.

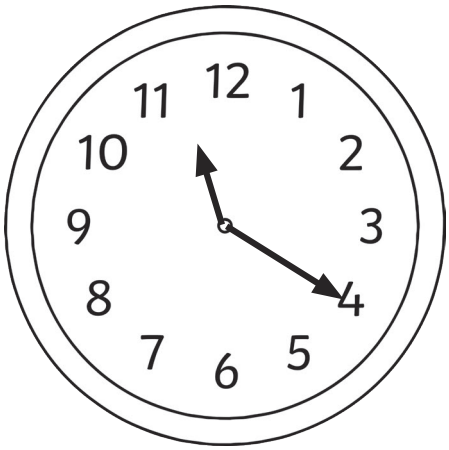

Twenty minutes past eleven.

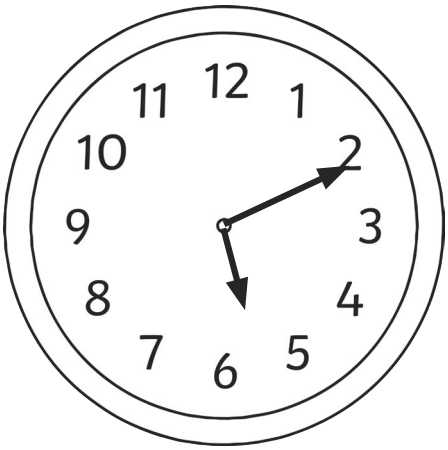

Ten minutes past five.

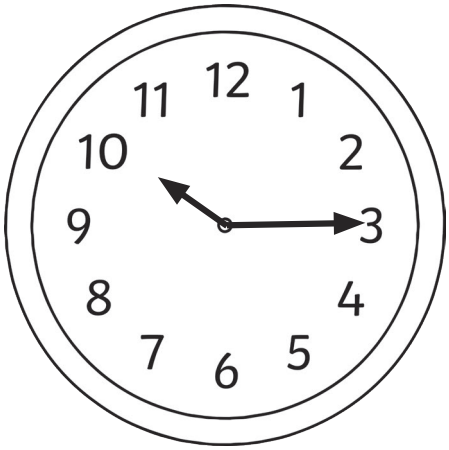

Quarter past ten.

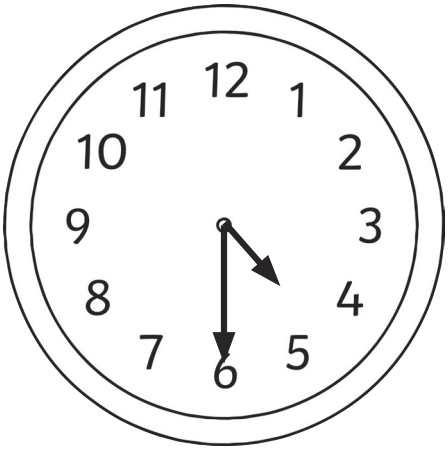

Half past four.

Tell the Time: Answers

Use a ruler to draw hands on the clock faces to show these times.

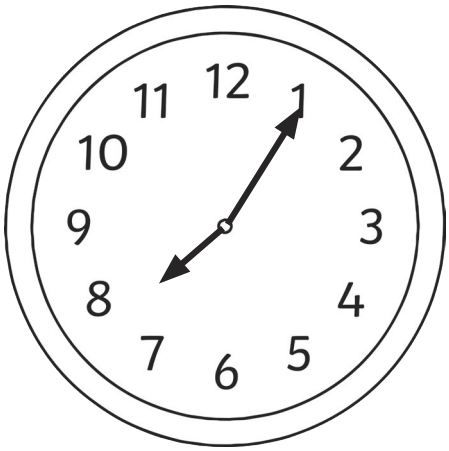

Five minutes past seven.

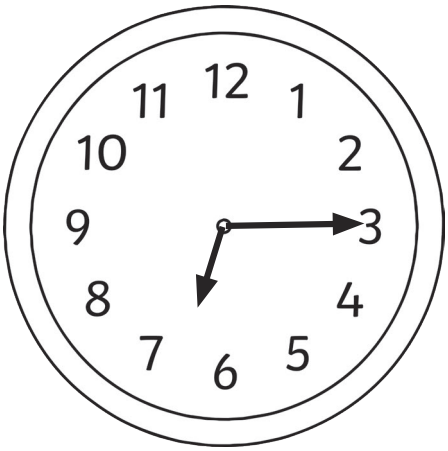

Quarter past six.

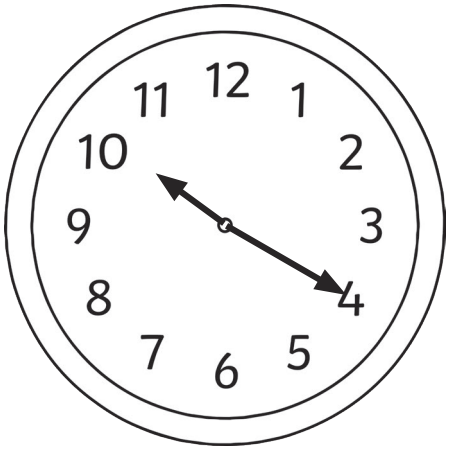

Twenty minutes past ten.

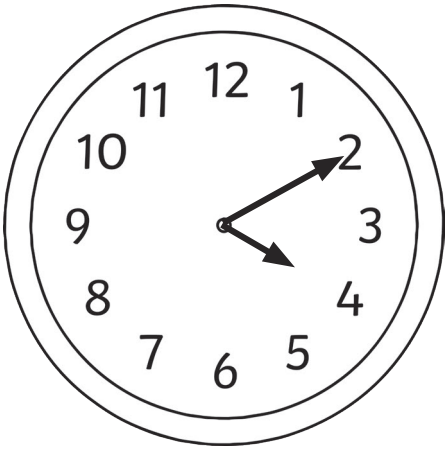

Ten minutes past four.

Tell the Time: Answers

Underneath each clock, write the time shown.

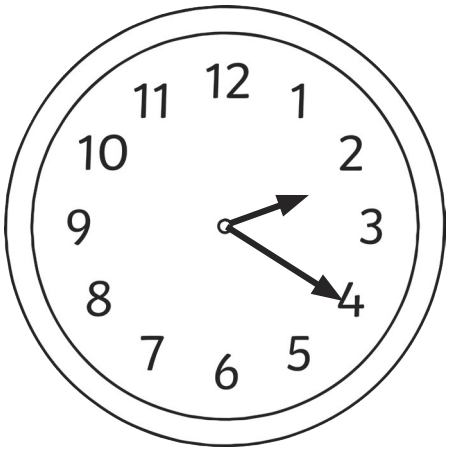

Twenty minutes past two.

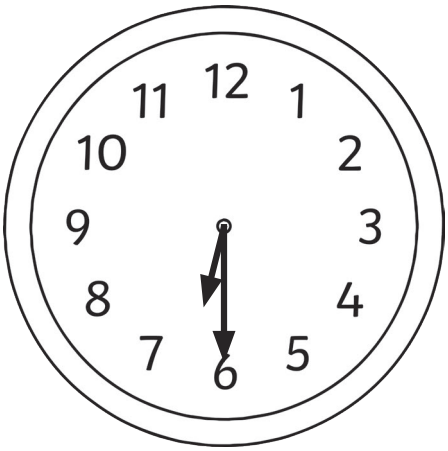

Half past six.

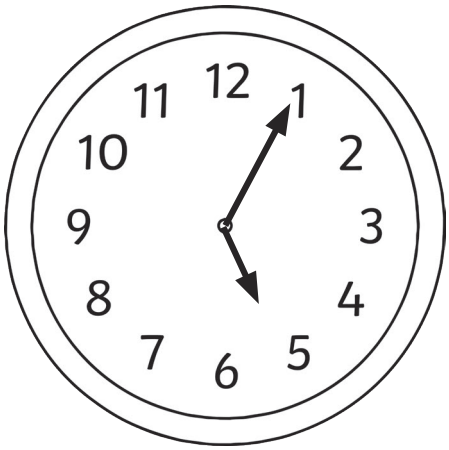

Five minutes past five.

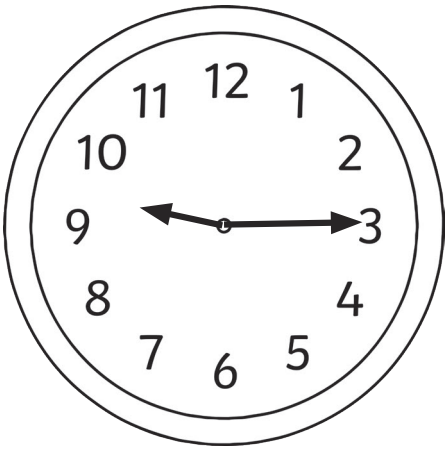

Quarter past nine.

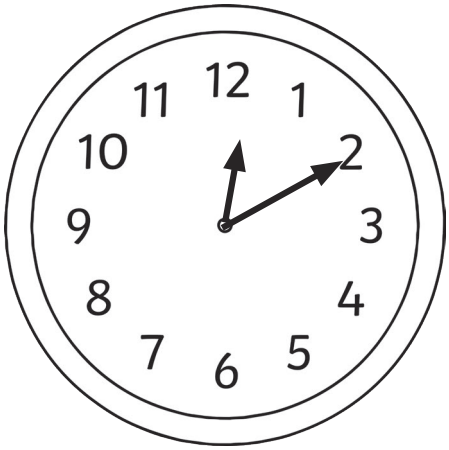

Ten minutes past twelve.

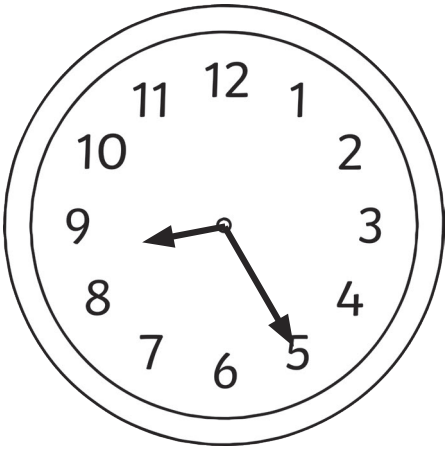

Twenty-five minutes past eight.

Tell the Time: Answers

Use a ruler to draw hands on the clock faces to show these times.

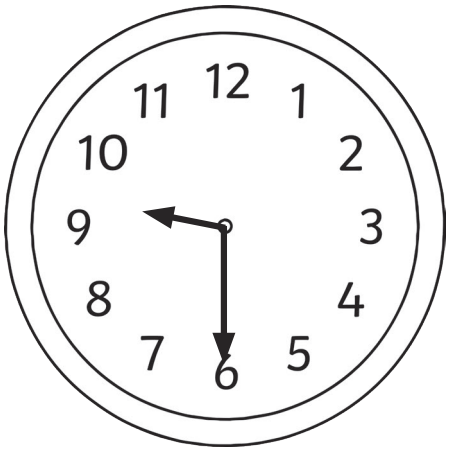

Half past nine.

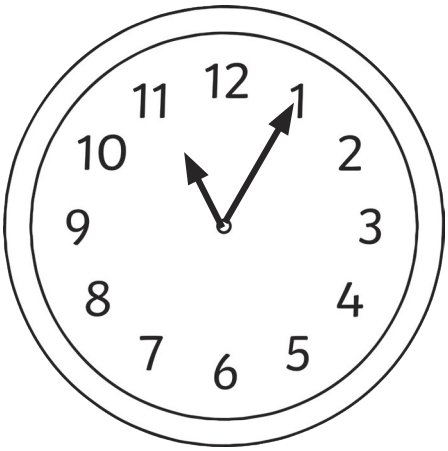

Five minutes past eleven.

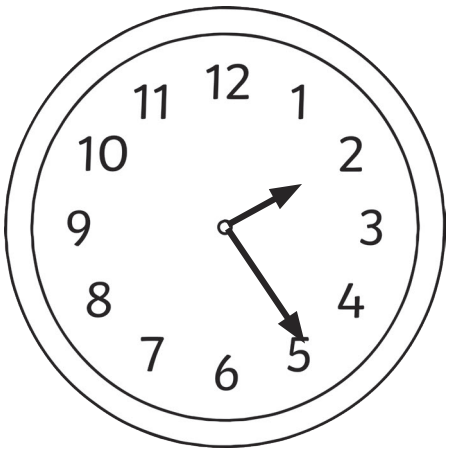

Twenty-five minutes past two.

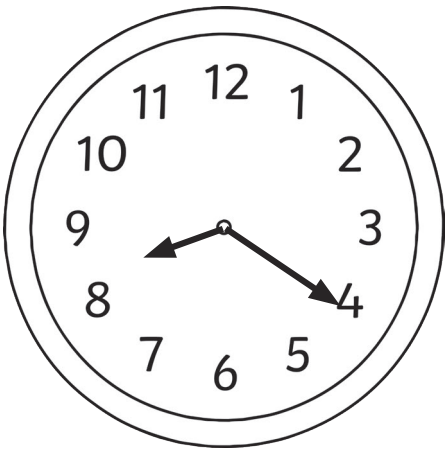

Twenty minutes past eight.

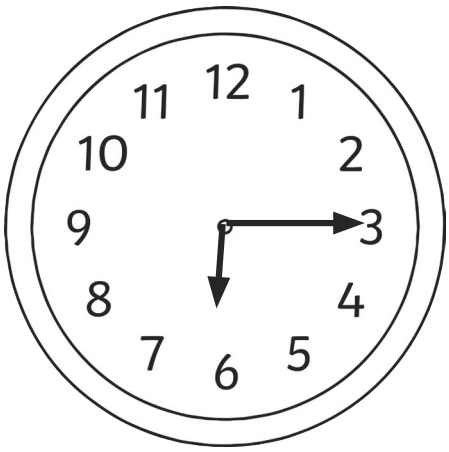

Quarter past six.

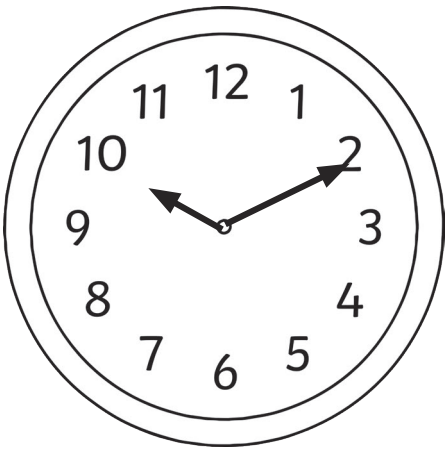

Ten minutes past ten.