LESSON 1

Making Angles

Lesson 1

In Focus

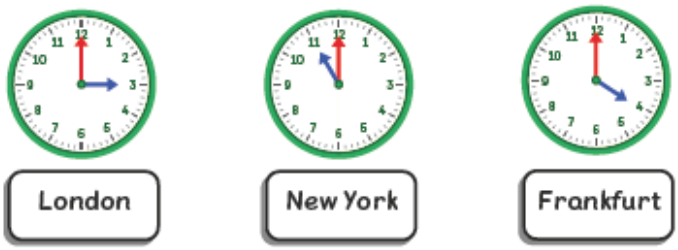

What can you say about the hour and minute hands on the three clocks?

Let's Learn

1

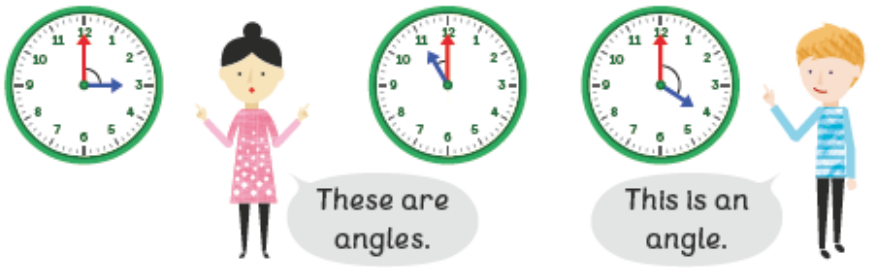

The hour and minute hands make an angle.

2

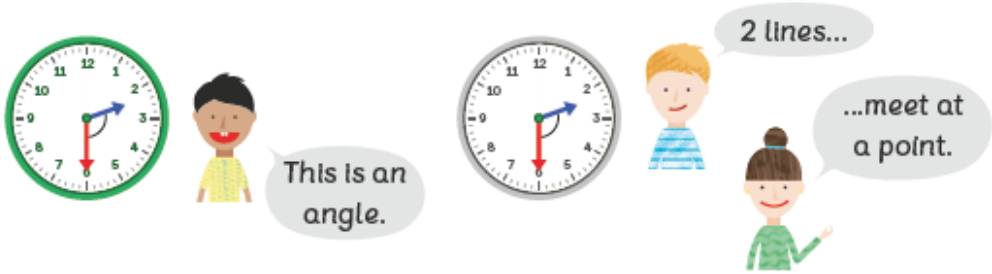

When two straight lines meet at a point, they make an angle.

3

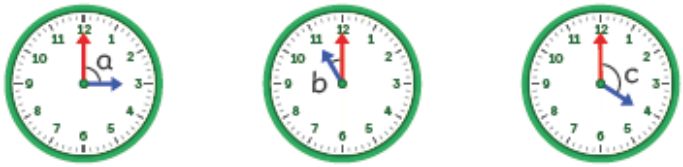

The hour and minute hands make different angles at different times.

Guided Practice

1 Use 2 pencils to make different angles.
Example

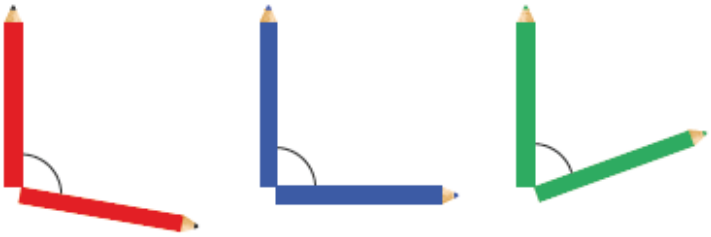

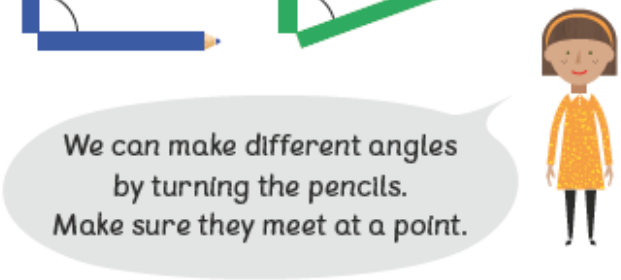

2

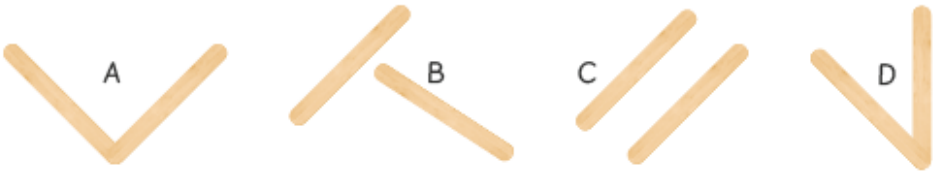

Look at the pairs of sticks below.

Which of these pairs do not form angles?

3

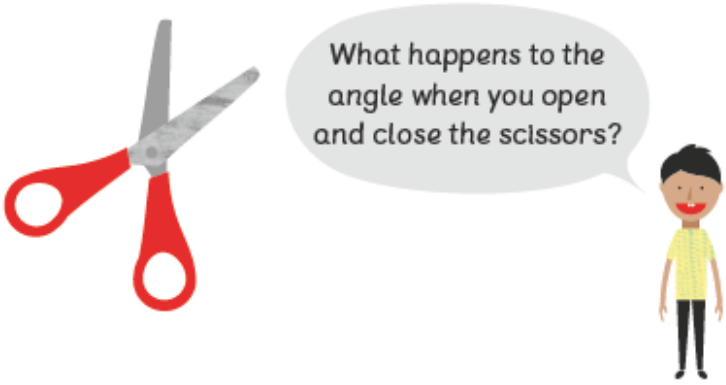

Where is an angle made by parts of a pair of scissors?

4

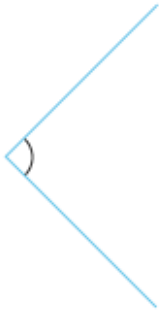

Holly drew 2 lines to make an angle.

(a) Draw 2 lines to make an angle smaller than the one Holly drew.

(b) Draw 2 lines to make an angle larger than the one Holly drew.

Complete Worksheet **1** • Page **135 – 138**

Name: _____ Class: _____ Date: _____

Worksheet 2

Making Angles

1 Mark all the angles that can be found in the figures below.
Example:

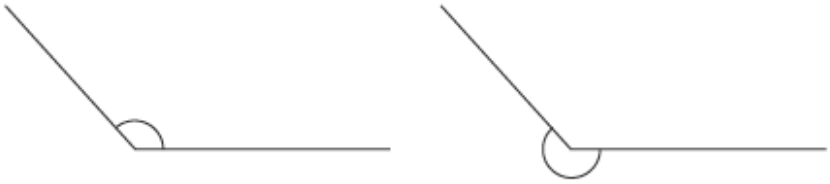

(a)

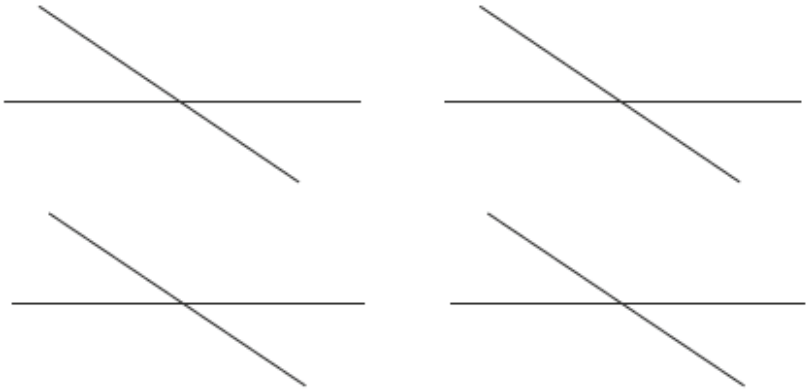

(b)

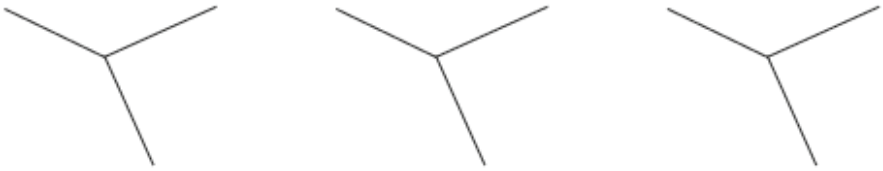

(c)

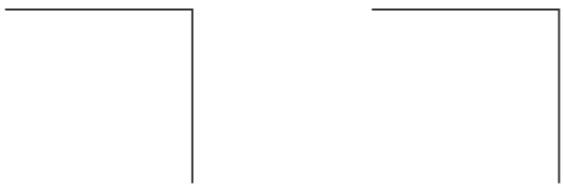

(d)

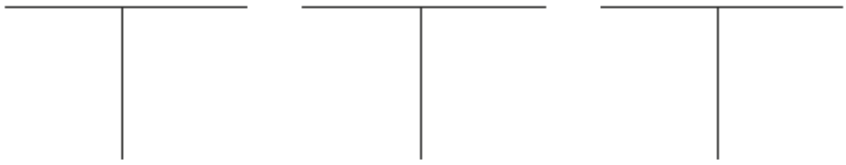

(e)

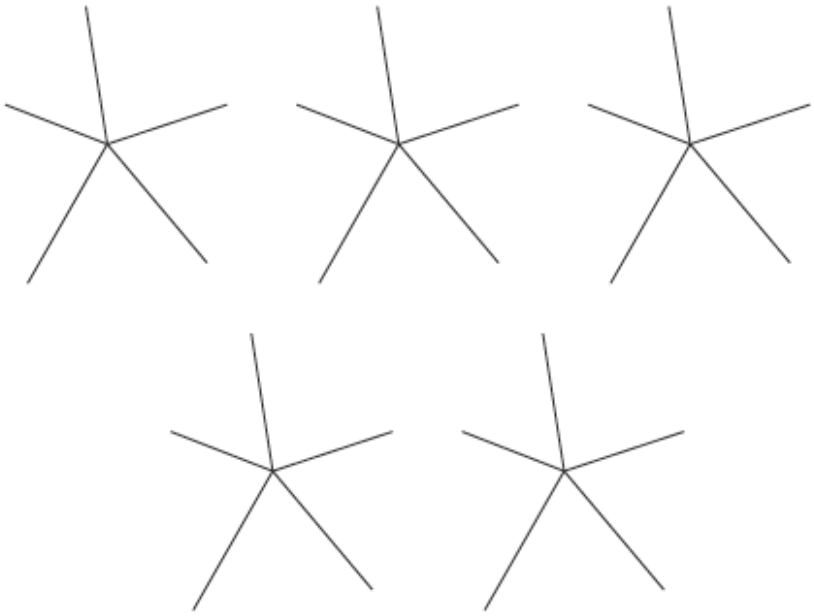

2 Circle the letters that have more than two angles.

O M E

X V

L H T

Write down two other letters not shown above that have more than two angles.

ANSWERS

Angles

Chapter 12

Name: _____ Class: _____ Date: _____

Worksheet 1

Making Angles

1 Each figure below is made up of two lines.
Circle the figures that form angles.

(a)

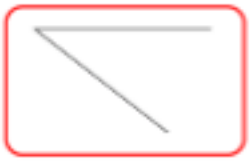

(b)

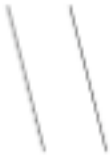

(c)

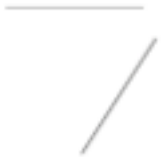

(d)

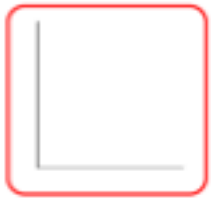

(e)

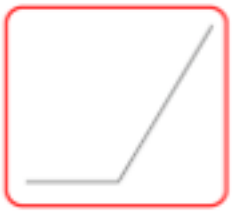

(f)

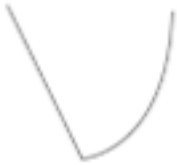

2 Put a tick (✓) for objects that make angles and put a cross (X) for objec
that do not make angles.

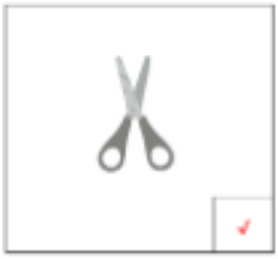
✓

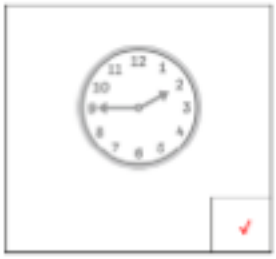
✓

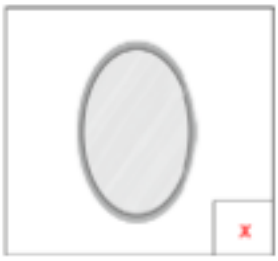
✗

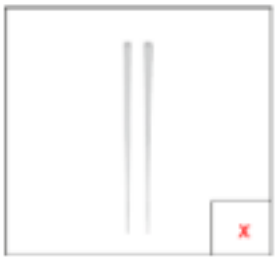
✗

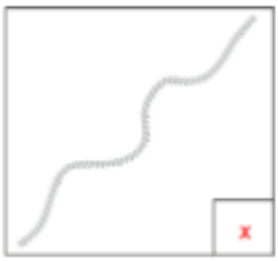
✗

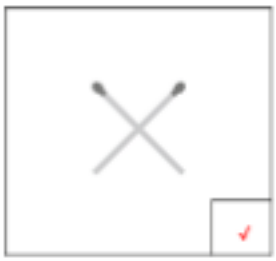
✓

3 Cross out the letters that do not form angles.

~~D~~ W

E N ~~U~~

~~S~~ T Z

Write down another letter not shown above that does not form angles.

Answers may vary.

4

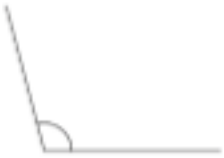

The figure below shows two lines forming an angle.

(a)

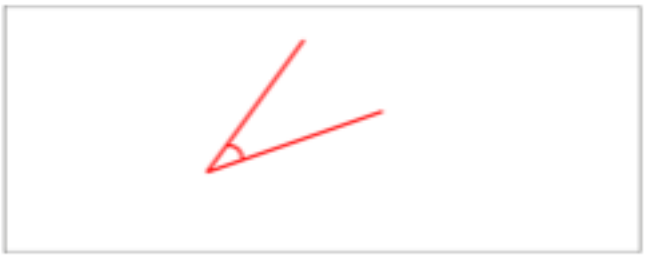

Draw two lines to make an angle smaller than the angle shown above. Mark the angle.

(b)

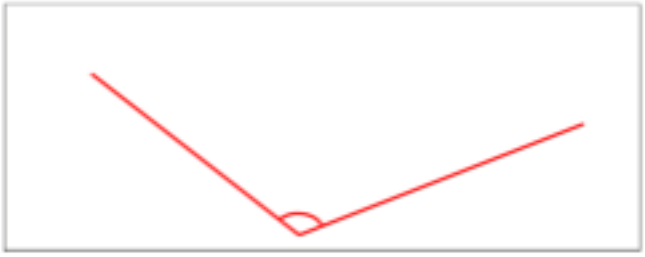

Draw two lines to make an angle larger than the angle shown above. Mark the angle.