Think together

1 How many 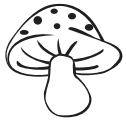 are there?

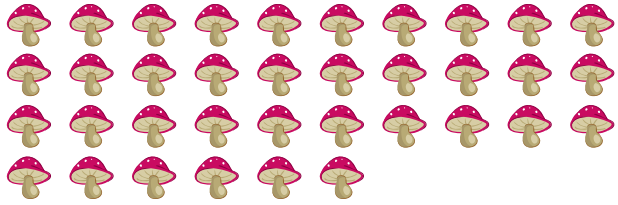

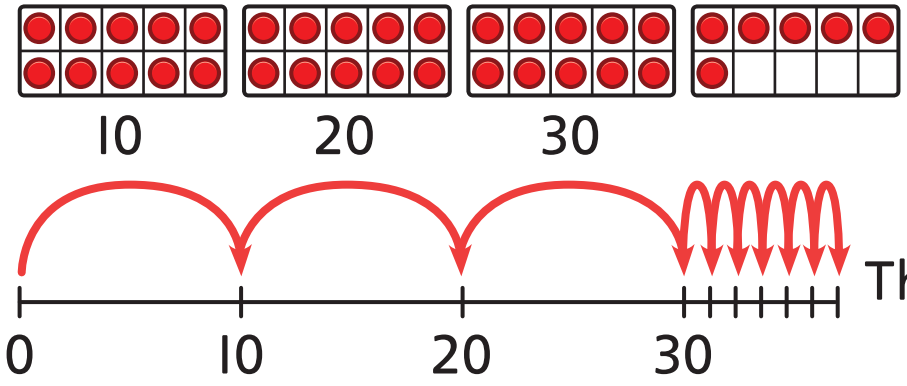

There are ☐ 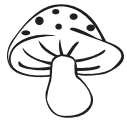 .

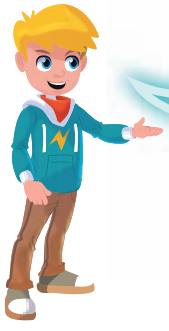

It's difficult to fit all these jumps on the number line.

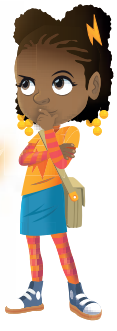

I think I could count the ones all in one go.

2 How many 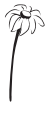 are there?

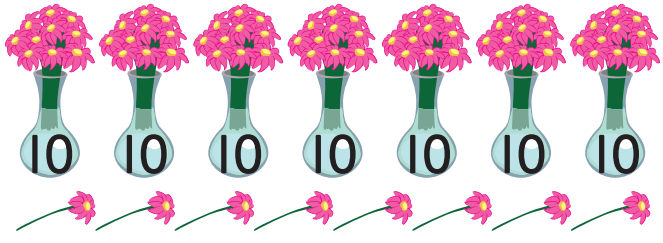

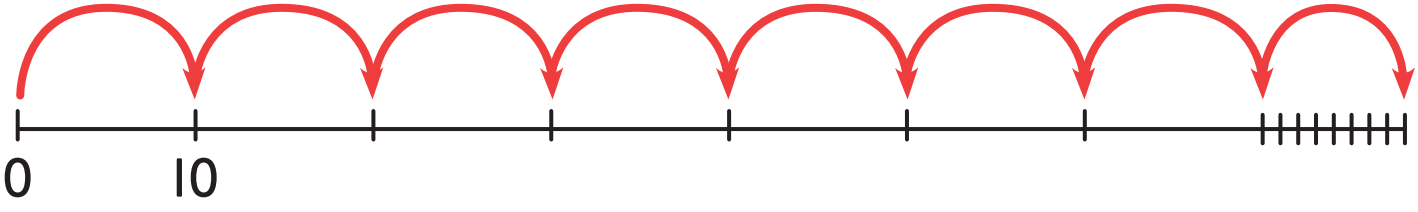

There are ☐ 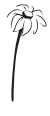 .

CHALLENGE

3 Find the mistakes.

There are 67 sweets in total.

a)

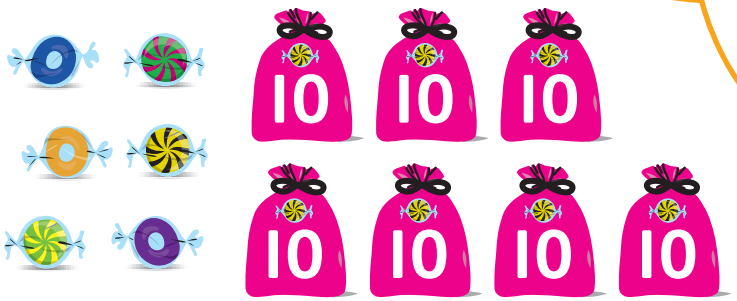

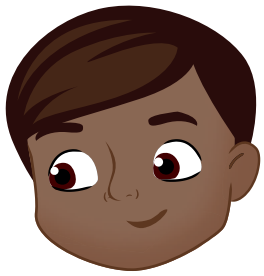

b)

50	51	53	54	55	56	57	58

c)

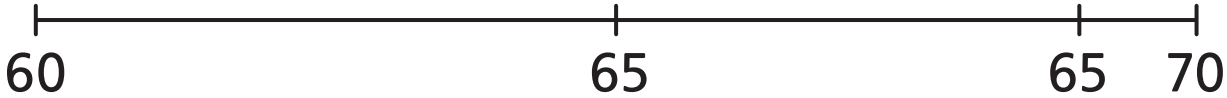

I think there is a number missing from the number track.

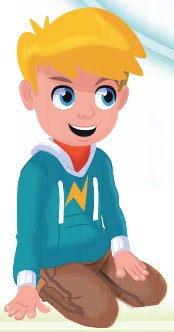

I think there is a mistake in each one.

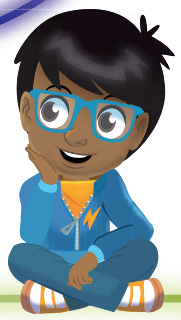

→ Practice book 1C p71