➜ Textbook 1B p88

Comparing numbers of objects

1 **a)** Circle who has the least 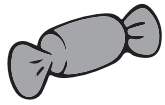 .

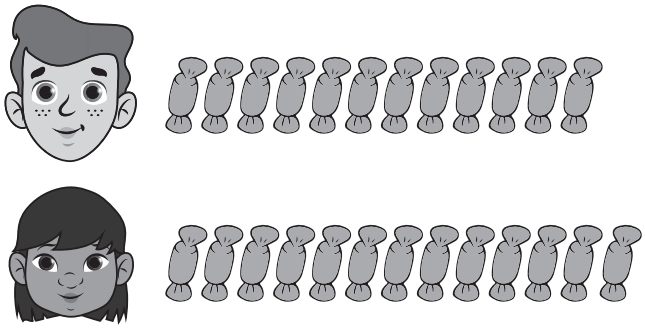

b) Circle the 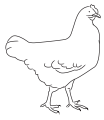 that has more 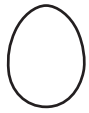 .

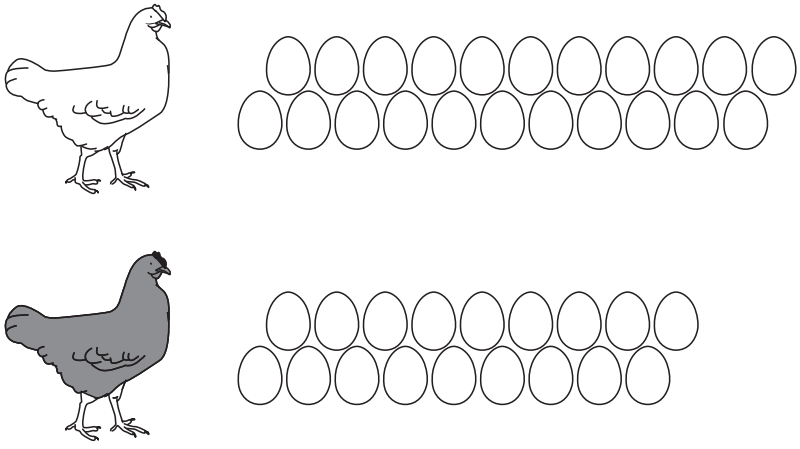

2 Compare the numbers below using < or >.

a) 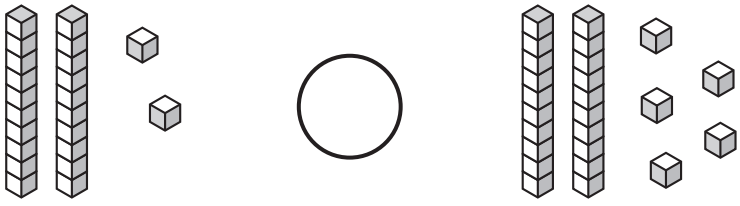

b) 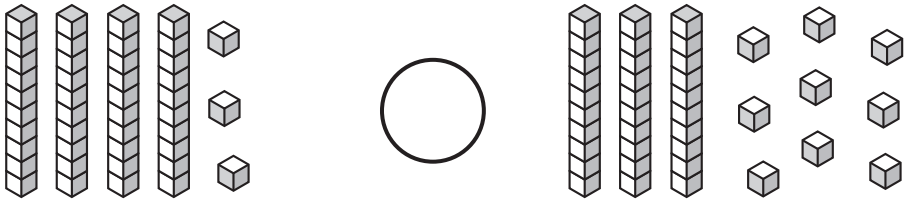

© Pearson Education Ltd 2018