Starter

Match up the words with the correct operation!

+

×

take away

subtract

times

minus

sum

plus

divide

group

share equally

multiply

add

lots of

difference between

÷

-

Today we are going to be completing the end of chapter 4 review!
Make sure you watch the YouTube video so you can hear the methods being talked through.
Before starting, we are going to recap some of the methods we have covered.

Repeated addition

5 x 4 = ___ + ___ + ___ + ___ + ___ = ____

27 x 5 = ____ x 5 + ____ x 5 = _____

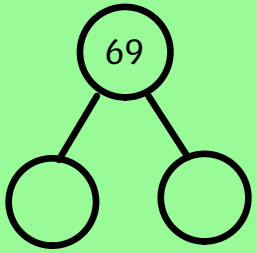

Partitioning

69 ÷ 3 =

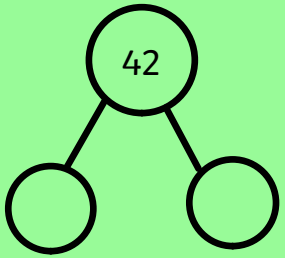

42 x 4 =

Short multiplication

325 x 5 =

$$\begin{array}{r} 325 \\ \times \quad 5 \\ \hline \\ \hline \end{array}$$

734 x 7 =

$$\begin{array}{r} 734 \\ \times \quad 7 \\ \hline \\ \hline \end{array}$$

Division

$82 \div 4 =$

$$4 \overline{\big) 82}$$

Word Problems
Using bar models

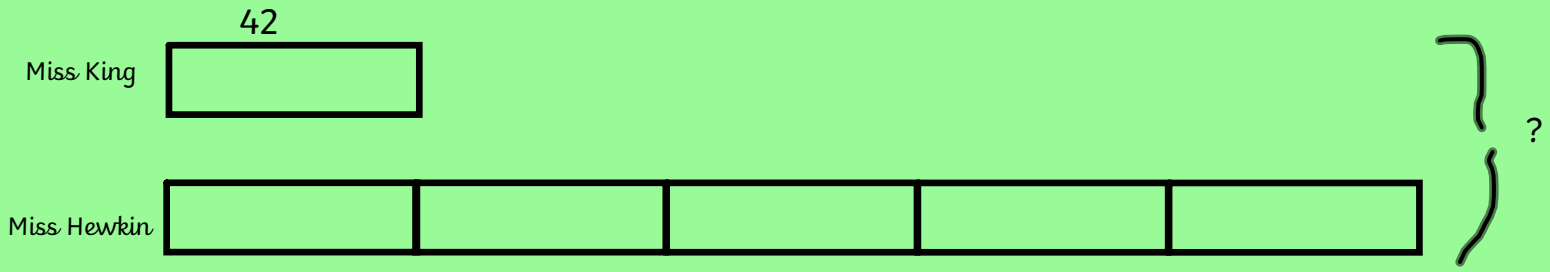

Miss King has 42 pencils. Miss Hewkin has 5 times as many pencils as Miss King. How many pencils do they have altogether?

Name: _____ Class: _____ Date: _____

Review 4

1 Fill in the blanks.

(a) 24 × 3 = ☐ + ☐ + ☐ = ☐

(b) 74 ÷ 2 = ☐ + ☐ = ☐

(c) 4 × 37 = 4 × ☐ + 4 × ☐ = ☐

(d) 83 × 8 = ☐ × 8 + ☐ × 8 = ☐

2 Match.

68 × 2	136
96 ÷ 3	13
55 × 8	120
4 × 30	32
96 ÷ 8	440
65 ÷ 5	12

3 Multiply.

(a) 86 × 2 = ☐

		8	6
×			2
	☐	☐	☐

(b) 57 × 3 = ☐

		5	7
×			3
	☐	☐	☐

(c) 64 × 4 = ☐

		6	4
×			4
	☐	☐	☐

(d) 43 × 8 = ☐

		4	3
×			8
	☐	☐	☐

4 Divide.

(a) 96 ÷ 2 = ☐

Work

(b) 78 ÷ 3 = ☐

Work

5 There are 85 yellow, blue and red files in a cabinet.
There are twice as many yellow files as blue files.
There are 3 more blue files than red files.
How many red files are there?

6 Hannah has 36 stickers.
Lulu has 4 times as many stickers as Hannah.
How many stickers do both girls have altogether?

7 Ravi has 51 coins.
He has 3 times as many coins as Sam.
How many coins do both the boys have?

8 There are 54 goldfish and guppies in an aquarium.
There are 16 more goldfish than guppies in the aquarium.
How many goldfish are there?

Answers!

Review 4

1 Fill in the blanks.

(a) $24 \times 3 = \boxed{24} + \boxed{24} + \boxed{24} = \boxed{72}$

(b) $74 \div 2 = \boxed{30} + \boxed{7} = \boxed{37}$

(c) $4 \times 37 = 4 \times \boxed{30} + 4 \times \boxed{7} = \boxed{148}$

(d) $83 \times 8 = \boxed{80} \times 8 + \boxed{3} \times 8 = \boxed{664}$

2

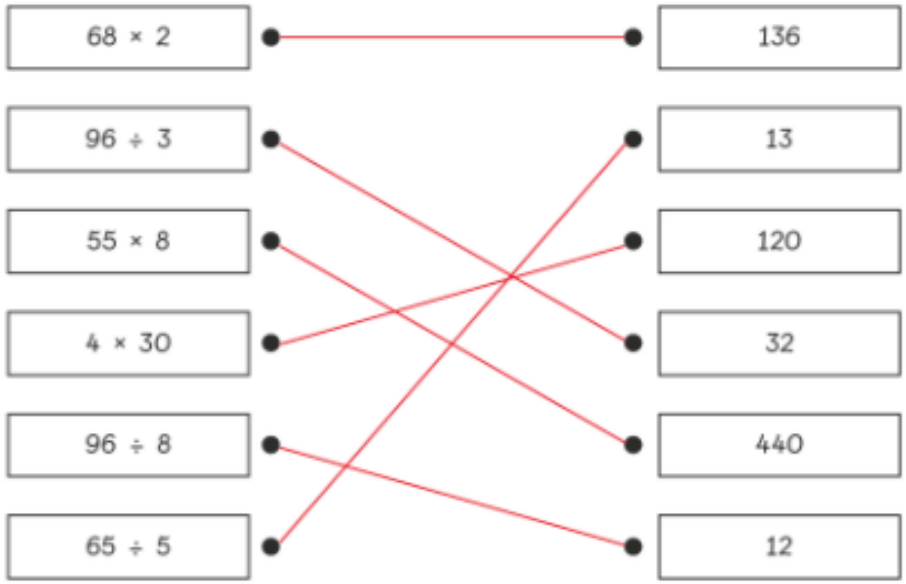

Match.

3 Multiply.

(a) 86 × 2 = **172**

		8^{1}	6
×			2
	1	7	2

(b) 57 × 3 = **171**

		5^{2}	7
×			3
	1	7	1

(c) 64 × 4 = **256**

		6^{1}	4
×			4
	2	5	6

(d) 43 × 8 = **344**

		4^{2}	3
×			8
	3	4	4

4 Divide.

(a) 96 ÷ 2 = **48**

Work

```
   4 8
2/9 6
  8 0
  1 6
  1 6
    0
```

(b) 78 ÷ 3 = **26**

Work

```
   2 6
3/7 8
  6 0
  1 8
  1 8
    0
```

5

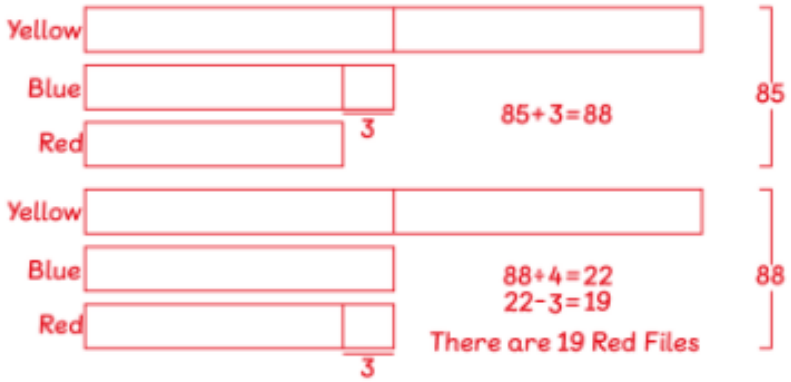

There are 85 yellow, blue and red files in a cabinet.
There are twice as many yellow files as blue files.
There are 3 more blue files than red files.
How many red files are there?

6

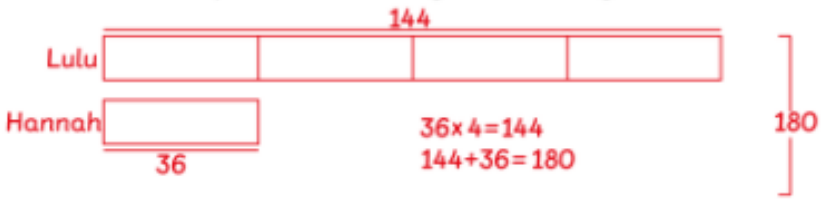

Hannah has 36 stickers.
Lulu has 4 times as many stickers as Hannah.
How many stickers do both girls have altogether?

The girls have 180 stickers altogether

7

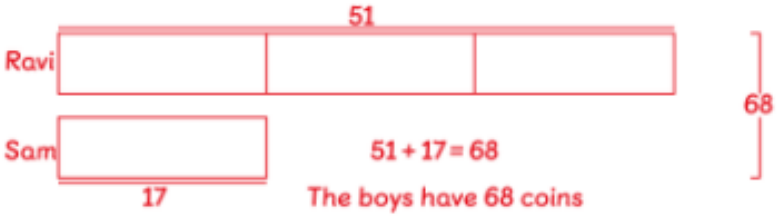

Ravi has 51 coins.
He has 3 times as many coins as Sam.
How many coins do both the boys have?

51 + 17 = 68

The boys have 68 coins

8

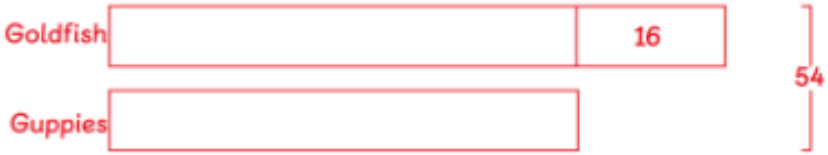

There are 54 goldfish and guppies in an aquarium.
There are 16 more goldfish than guppies in the aquarium.
How many goldfish are there?

54 - 16 = 38
38 ÷ 2 = 19
19 + 16 = 35

There are 35 Goldfish