Arrays

WALT: use arrays to solve multiplication problems.

Write a multiplication sentence for each array.

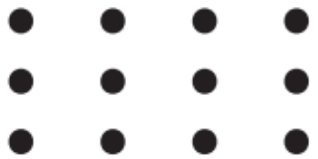	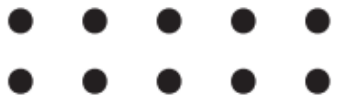	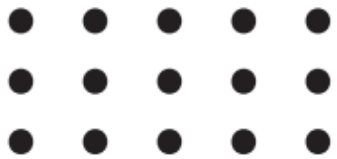
3 x 4 = 12 or 4 x 3 = 12		

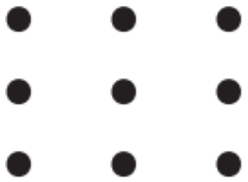	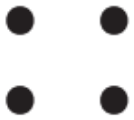	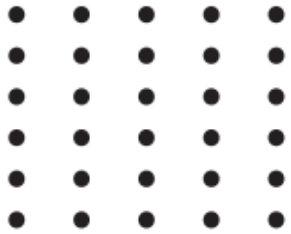

Write two multiplication sentences for each array.

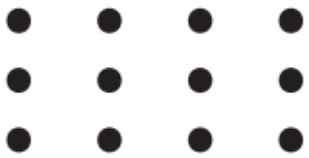	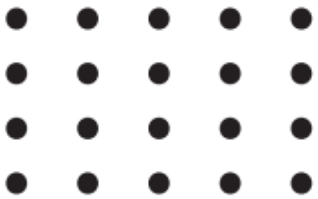	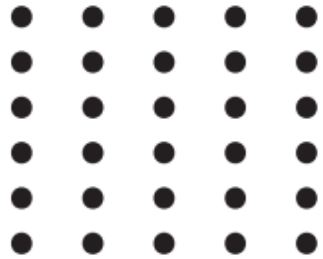
3 x 4 = 12 4 x 3 = 12		