Think MATHS
Created by Teacher's Pet

Yr 1 | Autumn | Week One | Day 3

Curriculum Area:
Number - Number Place Value

Main Teaching Focus:
Use the landmarks of 5s to help place other numbers on a washing line or bead bar.

Outcome:
Recognise missing numbers from a 1-20 number washing line.

Use knowledge of other numbers to place numbers on a line.

Find amounts more, less and in between numbers.

Suggested Starter:
Numerals 1 to 10

© Teacher's Pet 2019 www.tpet.co.uk

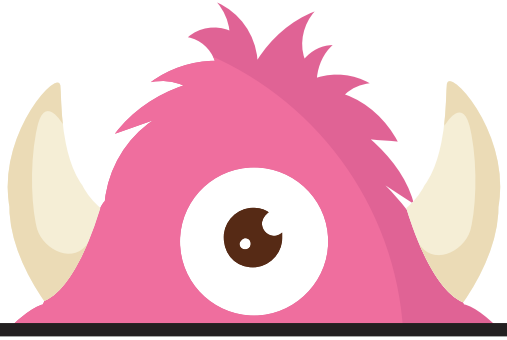

0

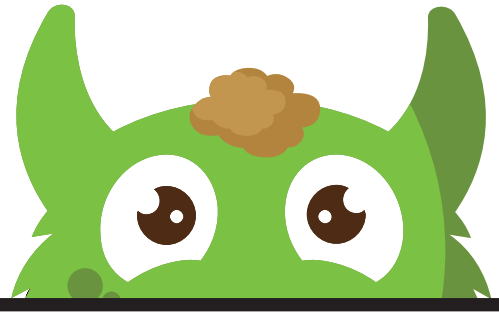

5

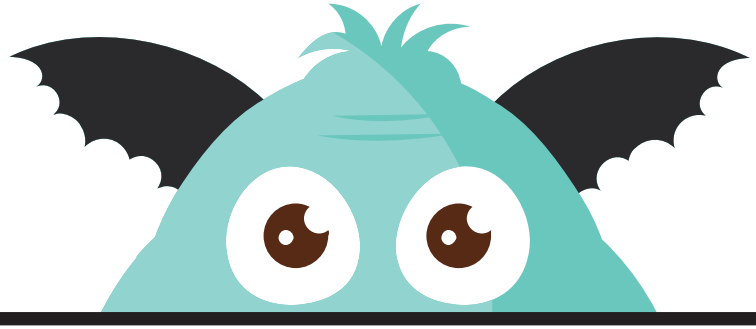

10

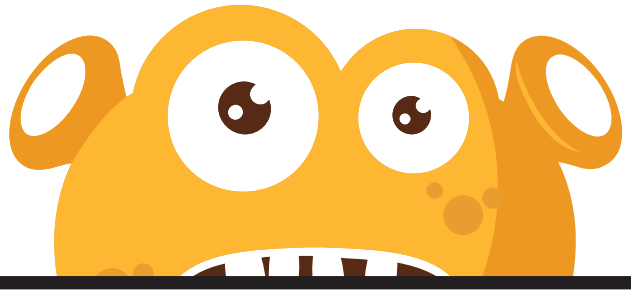

15

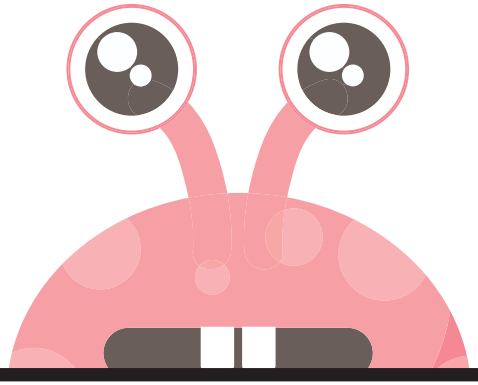

20

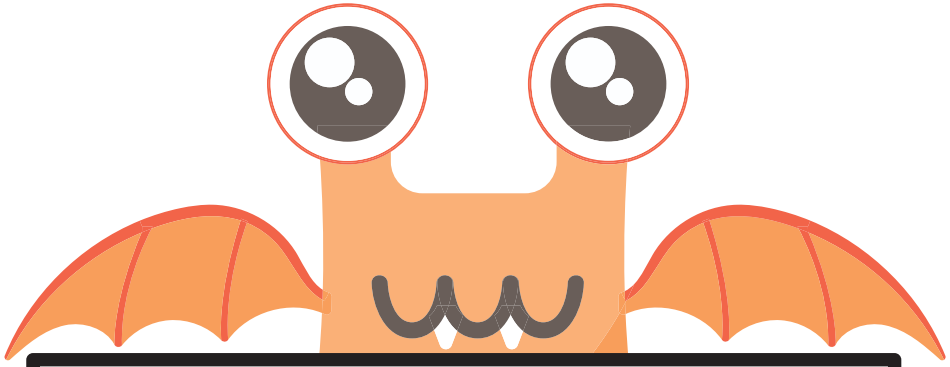

1

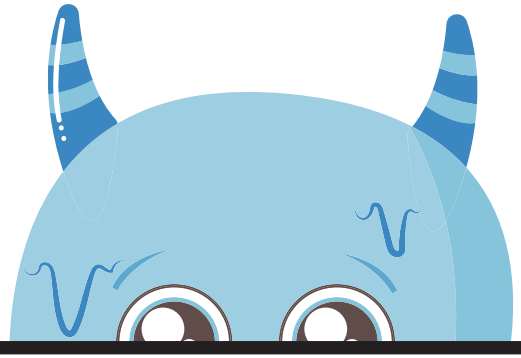

2

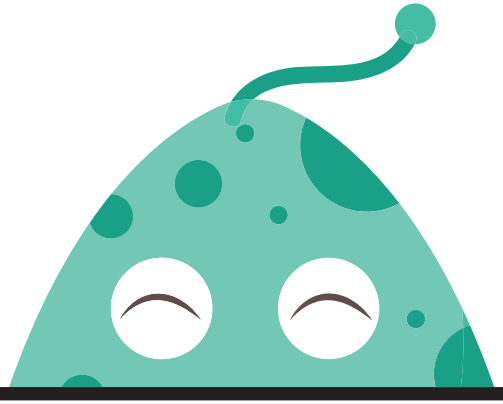

3

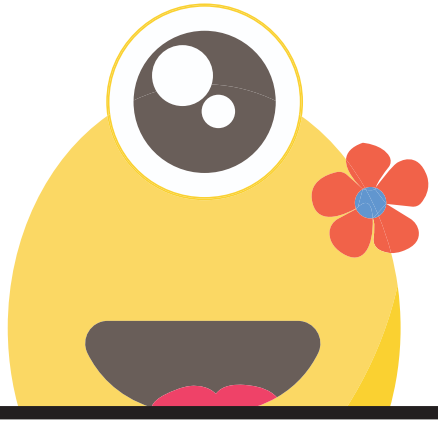

4

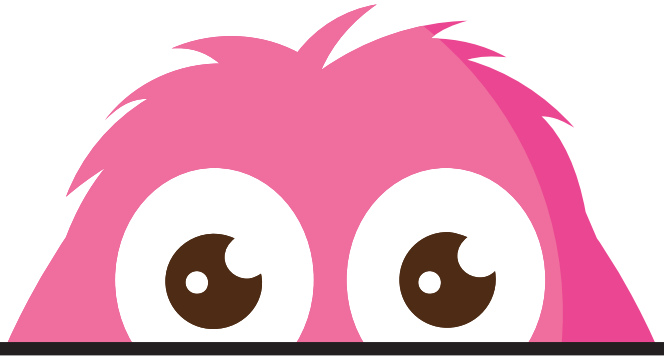

6

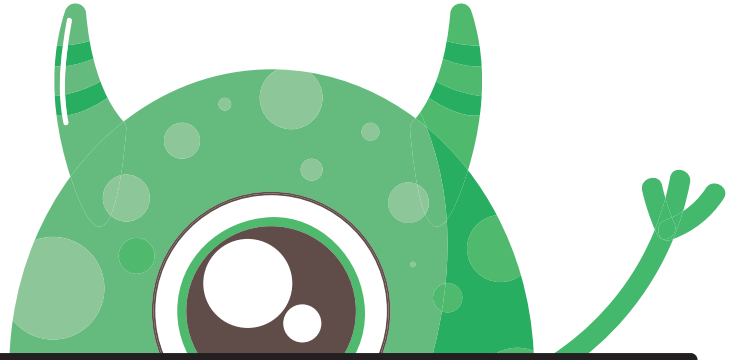

7

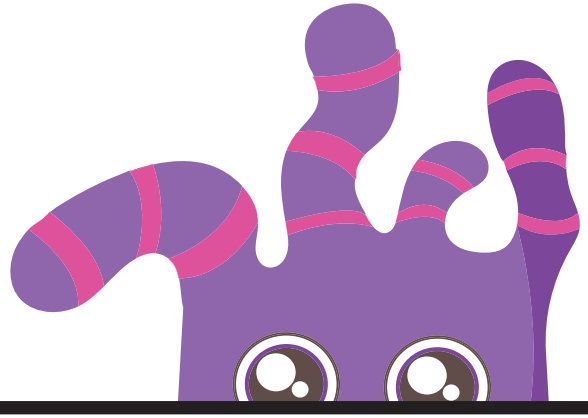

8

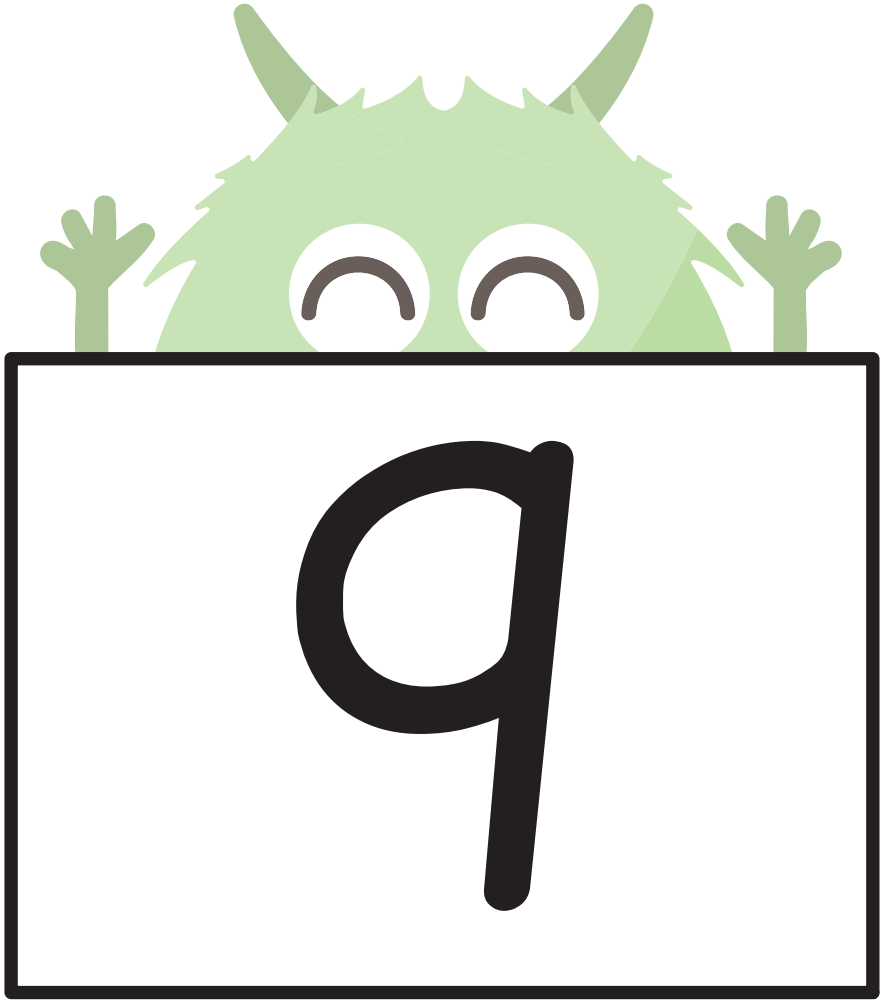
9

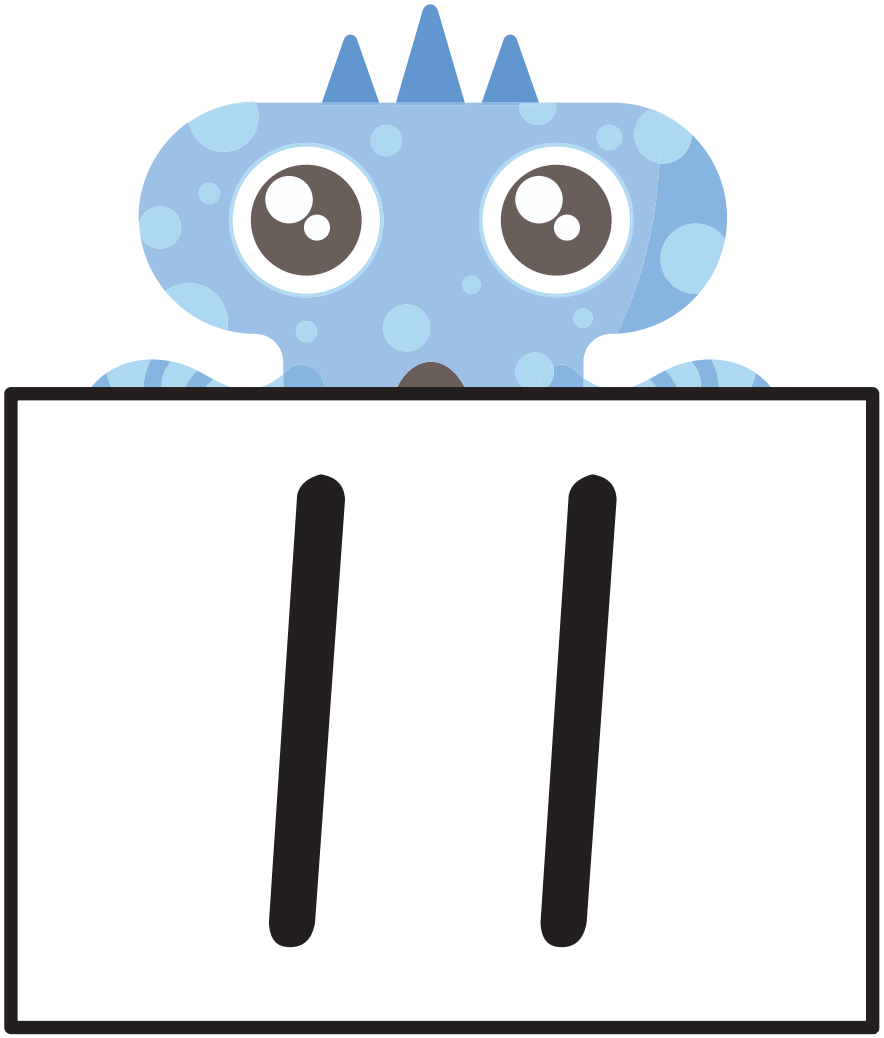
11

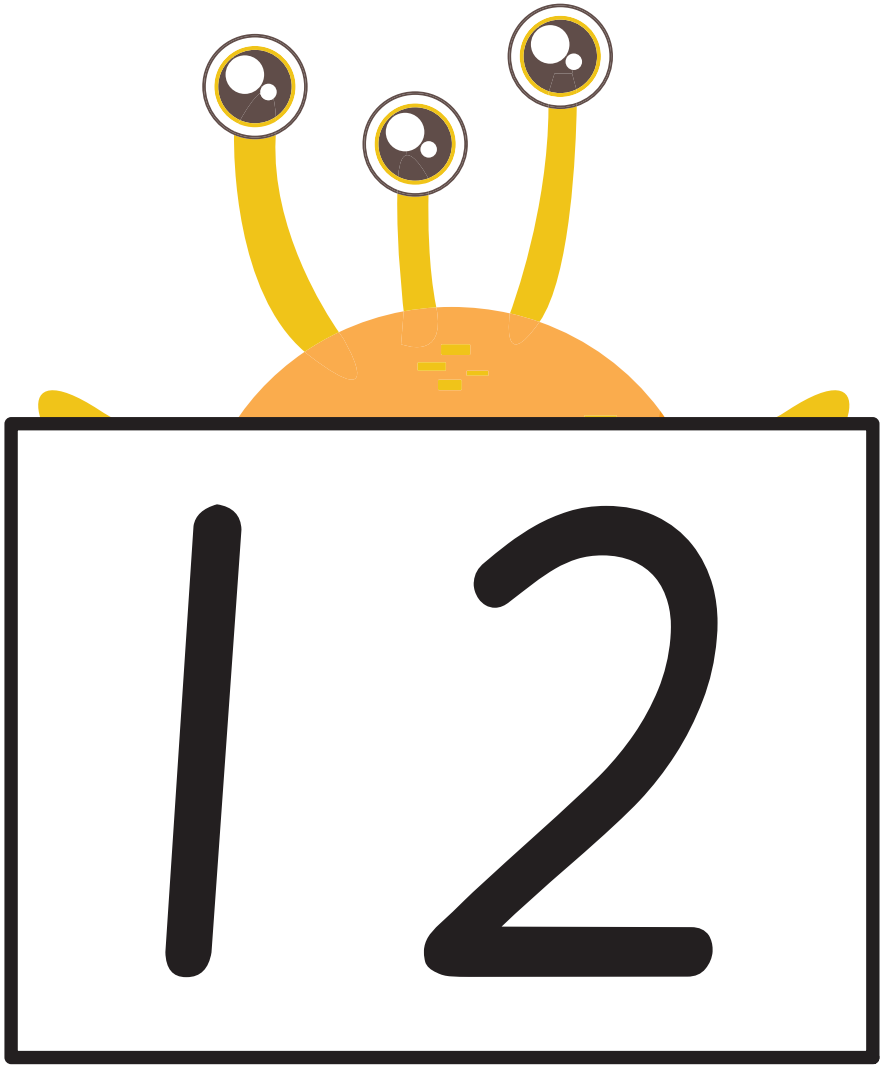
12

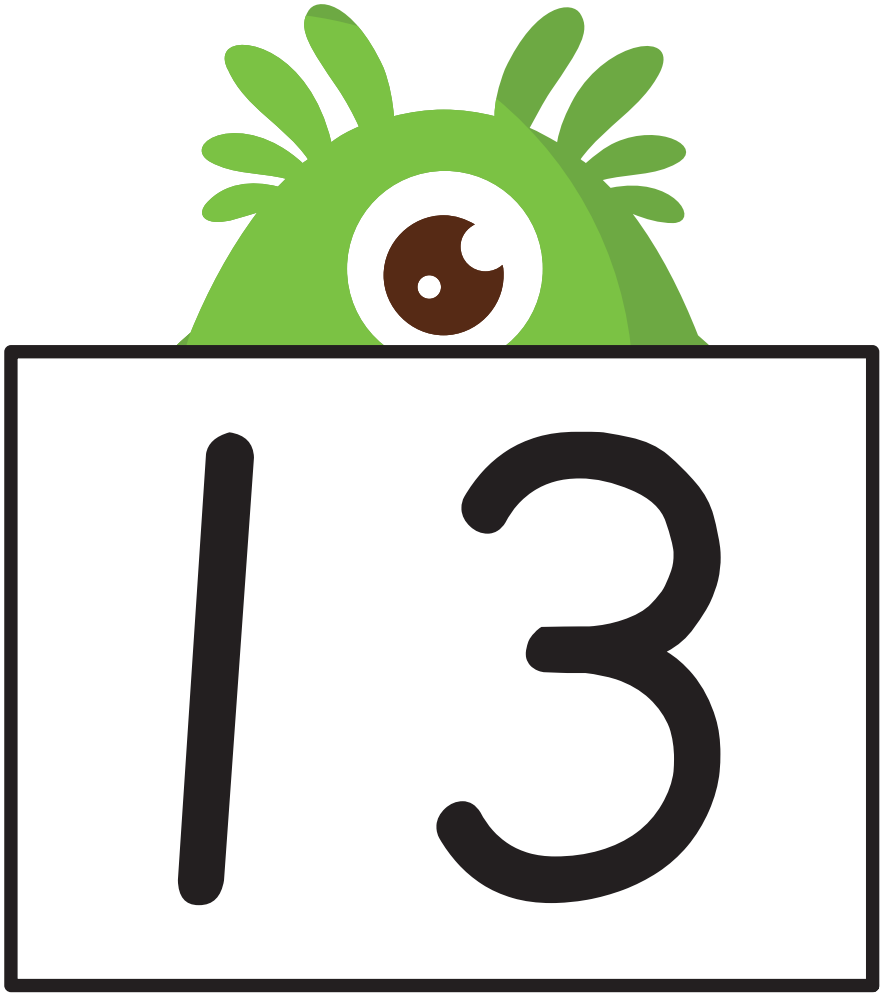
13

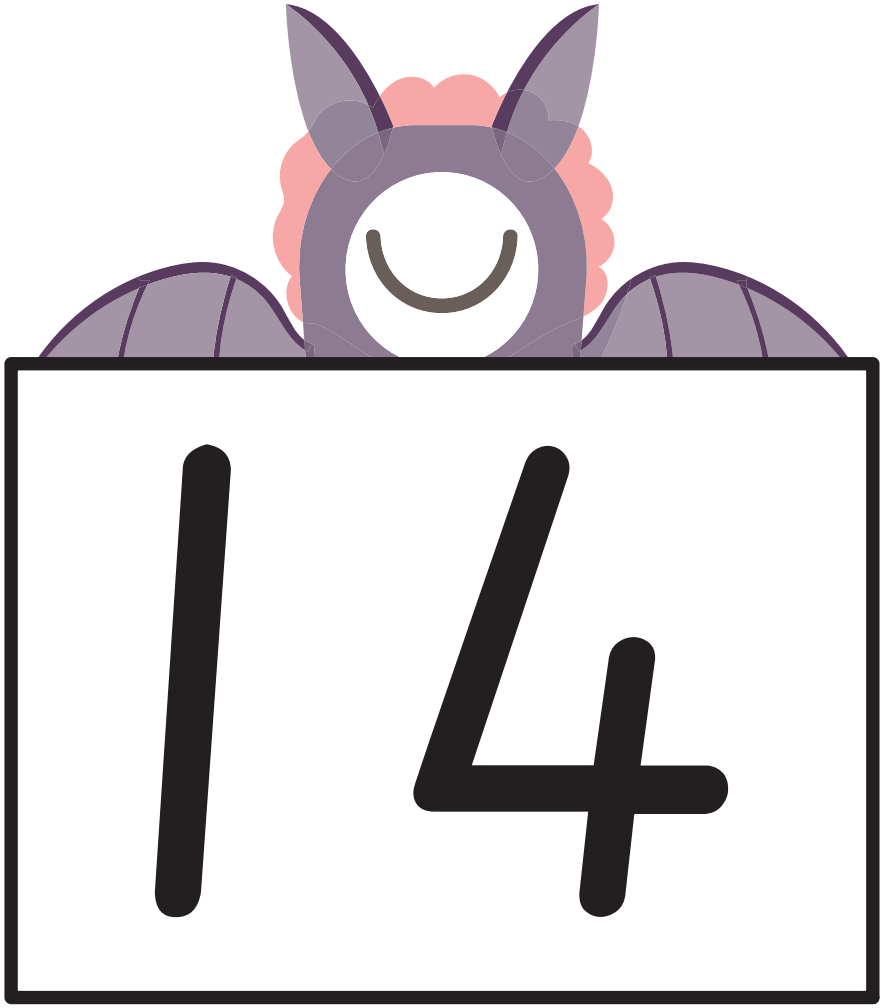
14

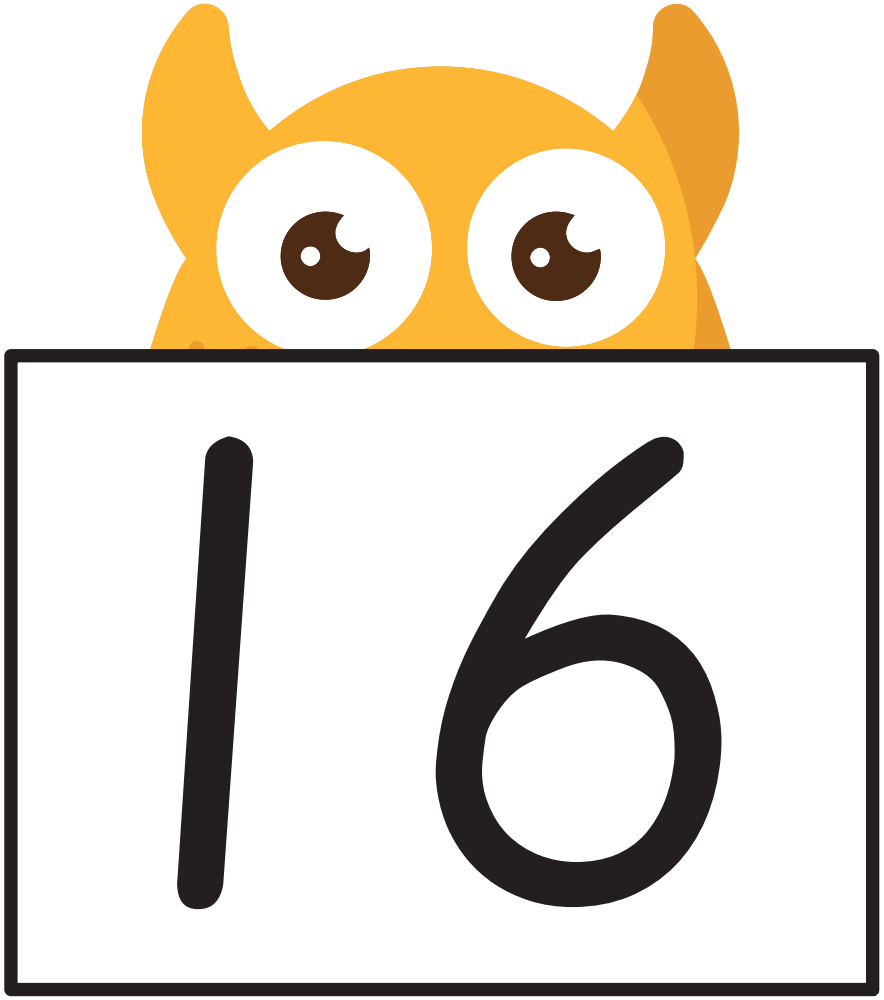
16

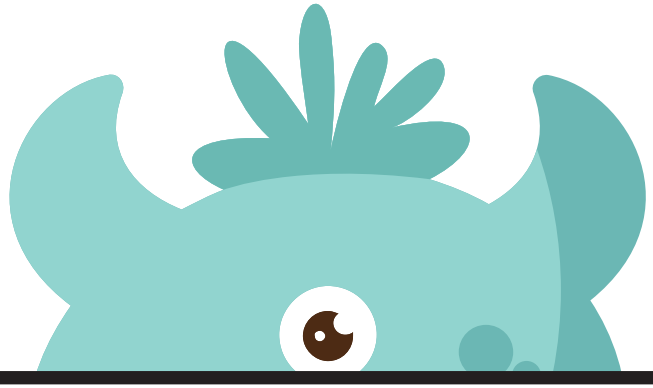

17

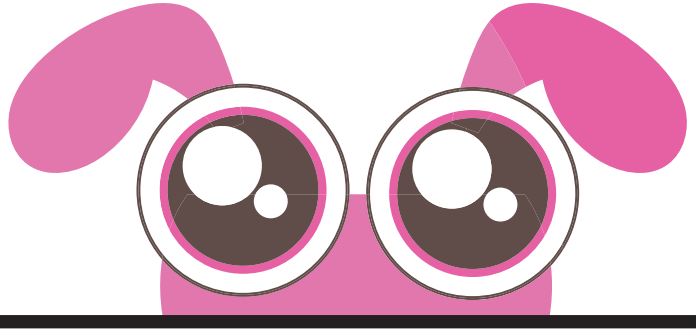

18

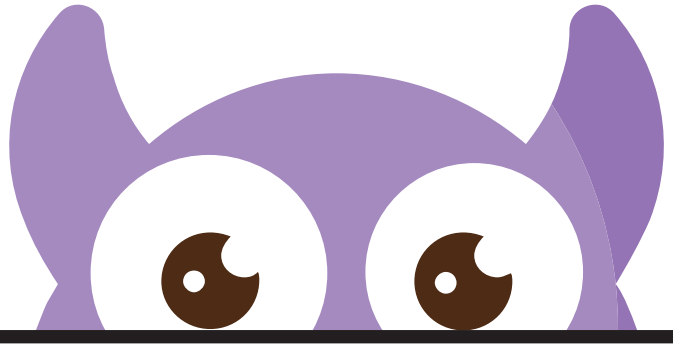

19

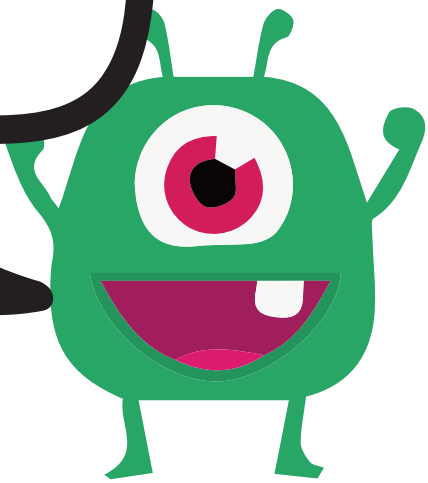

Which number is 1 more than 12?

© Teacher's Pet 2019 www.tpet.co.uk

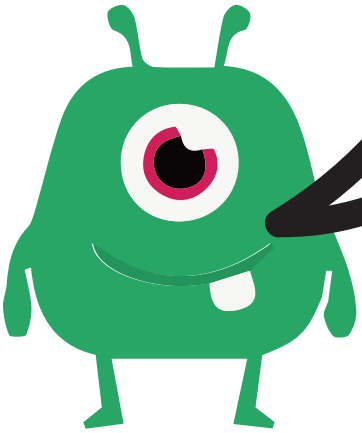

Which number is 1 more than 18?

© Teacher's Pet 2019 www.tpet.co.uk

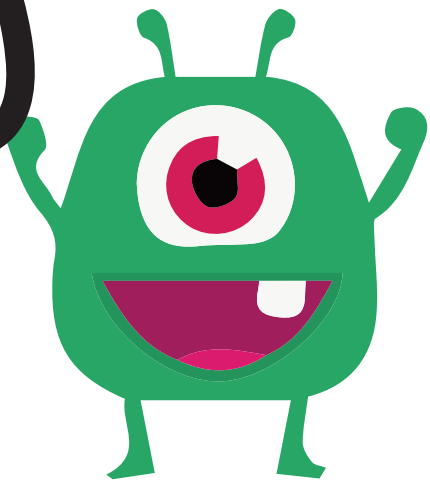

Which number is 1 less than 9?

© Teacher's Pet 2019 www.tpet.co.uk

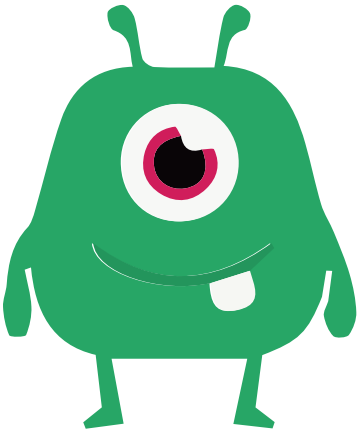

Which number is 1 less than 17?

© Teacher's Pet 2019 www.tpet.co.uk

Which number is 2 more than 7?

© Teacher's Pet 2019 www.tpet.co.uk

Which number is 2 less than 15?

© Teacher's Pet 2019 www.tpet.co.uk

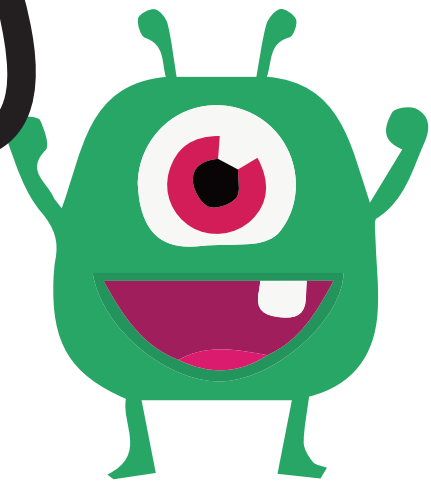

Which number is between 13 and 15?

© Teacher's Pet 2019 www.tpet.co.uk

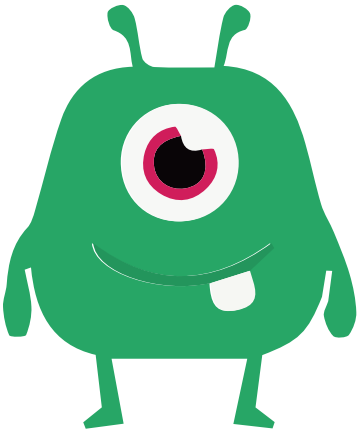

Which number is between 18 and 20?

© Teacher's Pet 2019 www.tpet.co.uk