2ce386ec-2667-438c-920d-a54ef71658b1

Length and Height

Chapter 9

Name: _____ Class: _____ Date: _____

Worksheet 1

Comparing Height and Length

1 Circle the correct answer.

(a)

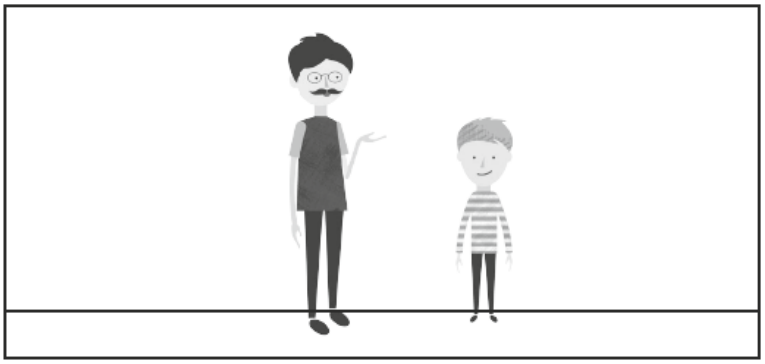

Who is taller?

(b)

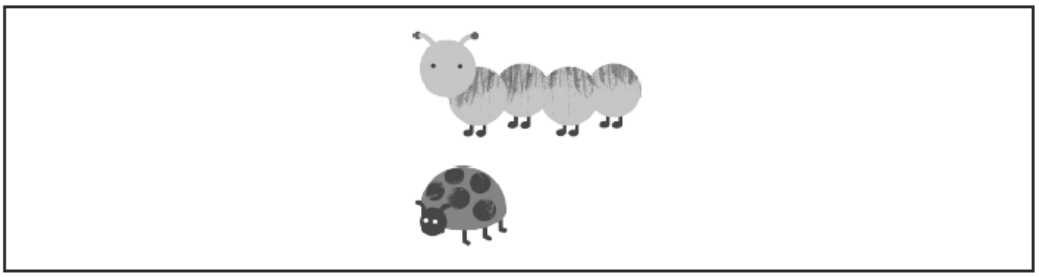

Which is shorter?

(c)

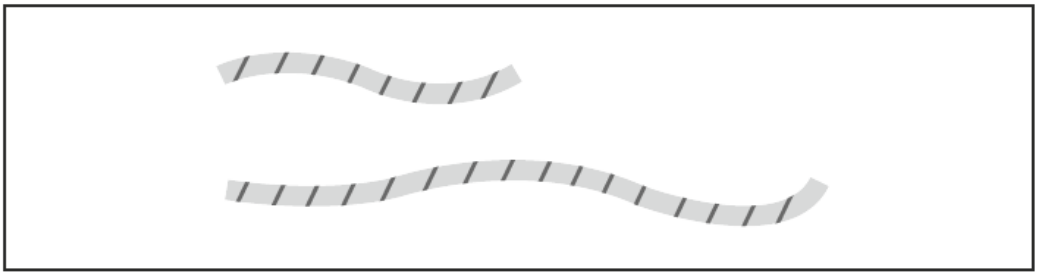

Which is longer?

Copyright © 2014 Maths — No Problem! and produced in collaboration with Shing Lee Publishers Pte Ltd.

2 Compare using **taller**, **longer** or **shorter**.

(a)

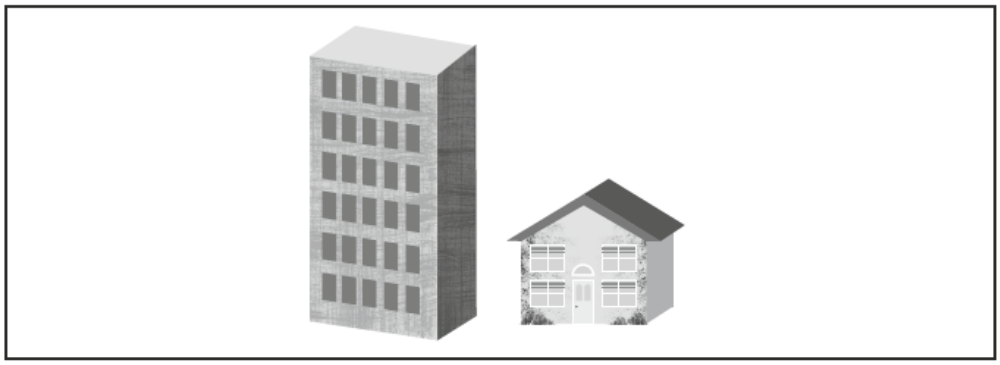

The house is _____ than the building.

The building is _____ than the house.

(b)

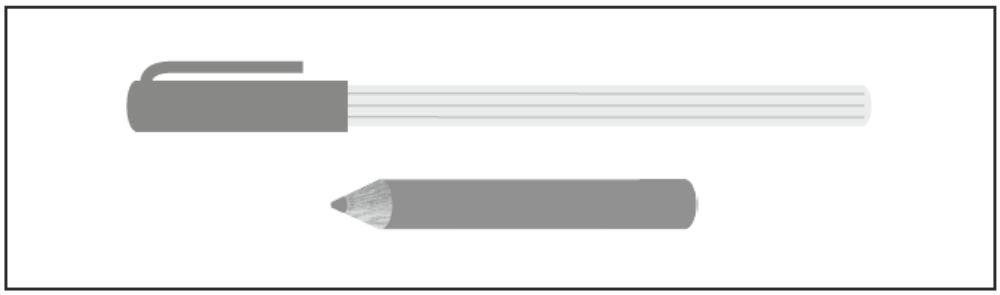

The pen is _____ than the pencil.

(c)

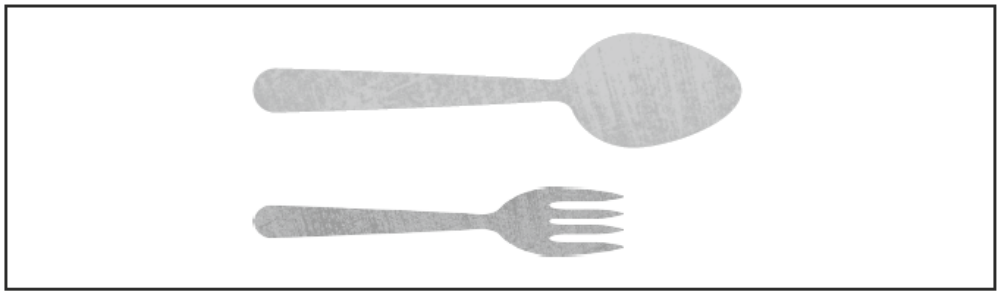

The spoon is _____ than the fork.

Copyright © 2014 Maths — No Problem! and produced in collaboration with Shing Lee Publishers Pte Ltd.

3 Draw

(a)

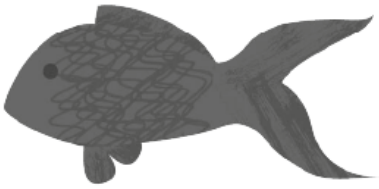

a shorter fish,

(b)

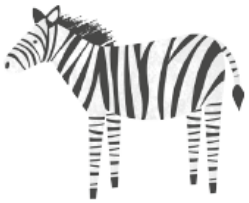

a taller animal,

(c)

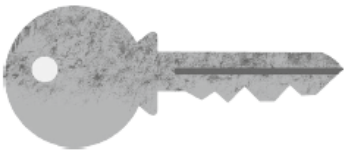

another key that is as long as the key below.

Copyright © 2014 Maths — No Problem! and produced in collaboration with Shing Lee Publishers Pte Ltd.

4 Arrange in order.

(a) Start with the longest.

spade 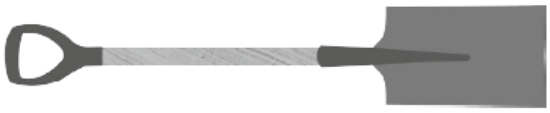

screwdriver 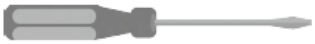

hammer 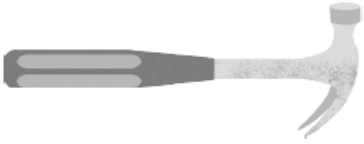

[ ] , [ ] , [ ]

longest → shortest

(b) Start with the shortest.

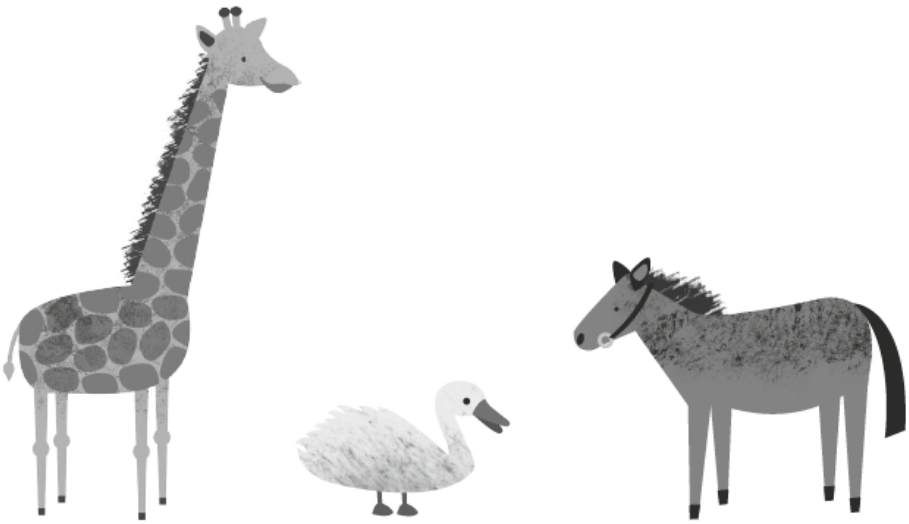

giraffe duck horse

[ ] , [ ] , [ ]

shortest → tallest

Copyright © 2014 Maths — No Problem! and produced in collaboration with Shing Lee Publishers Pte Ltd.