Identifying Number Pattern Rules

Work out what the number pattern rule is for each of these patterns. The pattern might be increasing (addition +) or decreasing (subtraction −).

Use the rule to help you complete the number patterns.

14	18	22	____	____	____	**Rule:** _____
28	26	24	____	____	____	**Rule:** _____
65	____	75	80	____	____	**Rule:** _____
150	145	____	135	____	____	**Rule:** _____
36	30	24	____	____	____	**Rule:** _____
90	____	96	99	____	____	**Rule:** _____
201	211	221	____	____	____	**Rule:** _____
77	66	55	____	____	____	**Rule:** _____

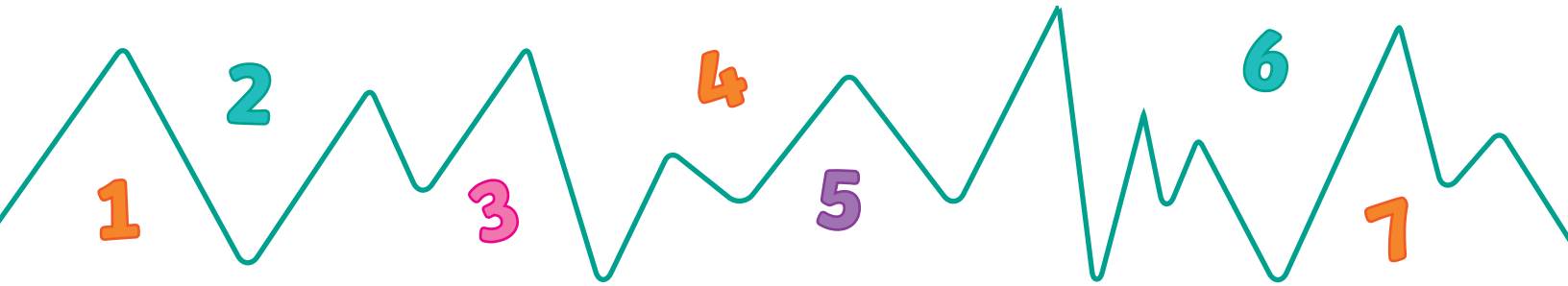

visit twinkl.com

Can you create your own tricky addition and subtraction number patterns?

Don't forget to write down the rule!

My addition number pattern rule: _____

My number pattern is: ___ ___ ___ ___ ___ ___

My subtraction number pattern rule: _____

My number pattern is: ___ ___ ___ ___ ___ ___

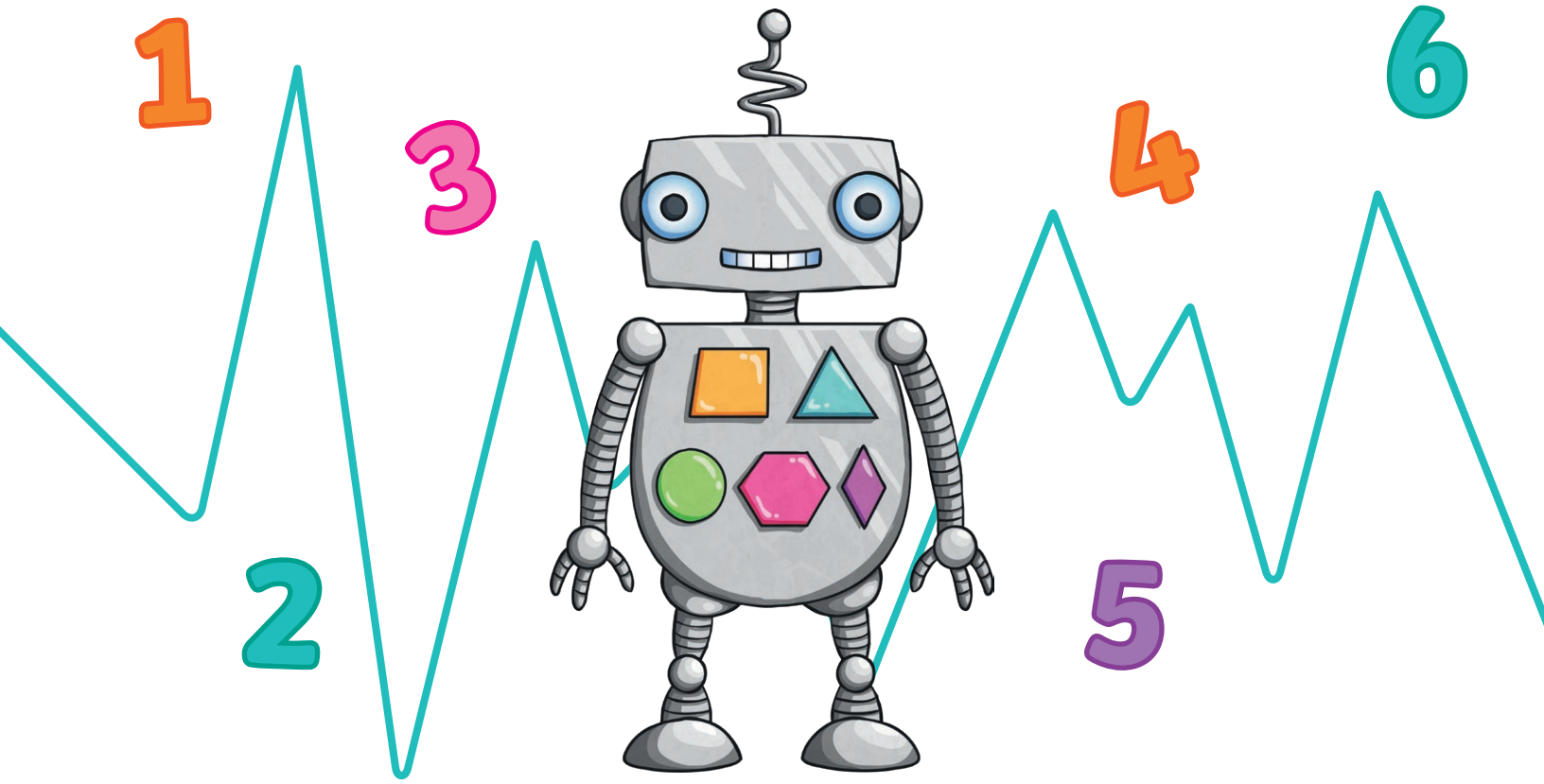

visit twinkl.com

Identifying Number Pattern Rules **Answers**

14	18	22	**26**	**30**	**34**	**Rule: +4**
28	26	24	**22**	**20**	**18**	**Rule: −2**
65	**70**	75	80	**85**	**90**	**Rule: +5**
150	145	**140**	135	**130**	**125**	**Rule: −5**
36	30	24	**18**	**12**	**6**	**Rule: −6**
90	**93**	96	99	**102**	**105**	**Rule: +3**
201	211	221	**231**	**241**	**251**	**Rule: +10**
77	66	55	**44**	**33**	**22**	**Rule: −11**

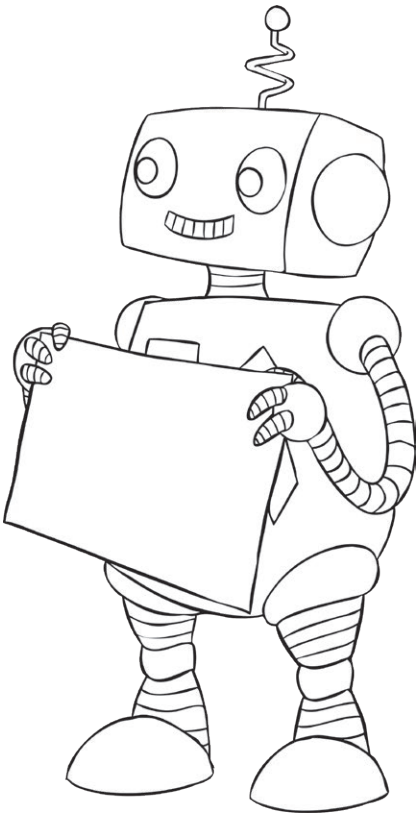

Identifying Number Pattern Rules

Work out what the number pattern rule is for each of these patterns. The pattern might be increasing (addition +) or decreasing (subtraction −).

Use the rule to help you complete the number patterns.

9	____	19	24	____	____	**Rule:** _____
48	44	____	____	32	____	**Rule:** _____
99	90	____	72	____	____	**Rule:** _____
110	130	____	170	____	____	**Rule:** _____
107	97	____	____	67	____	**Rule:** _____
36	42	____	54	____	____	**Rule:** _____
24	36	48	____	____	____	**Rule:** _____
235	233	____	229	____	____	**Rule:** _____

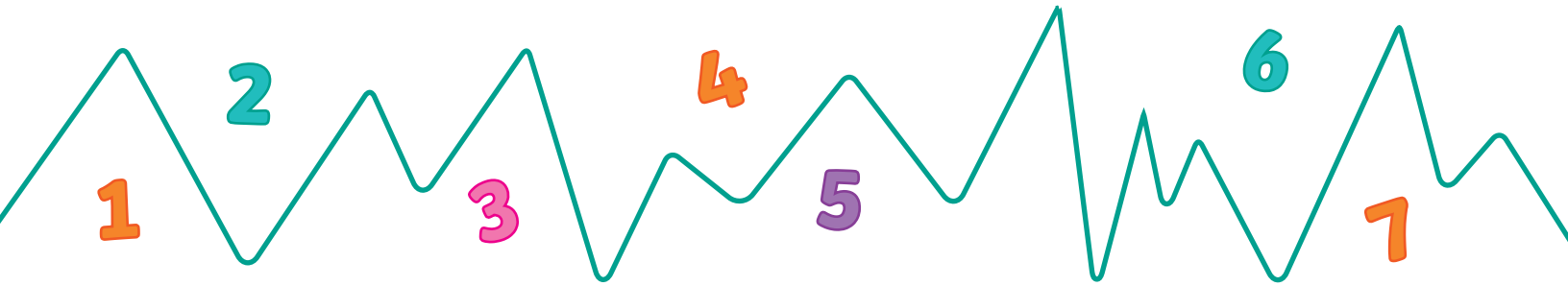

visit twinkl.com

Can you create your own tricky addition and subtraction number patterns?

Don't forget to write down the rule!

My addition number pattern rule: _____

My number pattern is: ___ ___ ___ ___ ___ ___

My subtraction number pattern rule: _____

My number pattern is: ___ ___ ___ ___ ___ ___

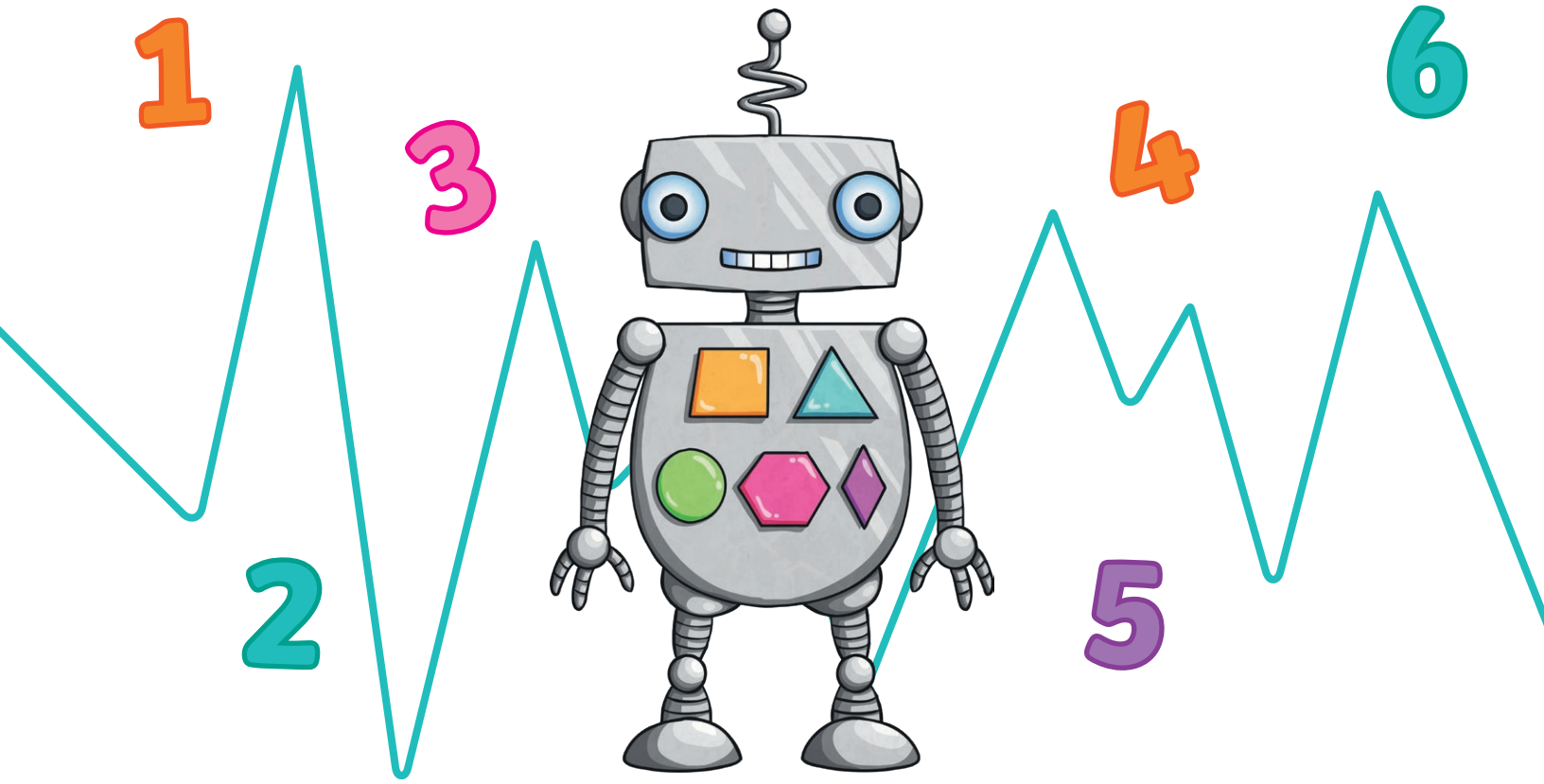

visit twinkl.com

Identifying Number Pattern Rules **Answers**

9	**14**	19	24	**29**	**34**	**Rule: +5**
48	44	**40**	**36**	32	**28**	**Rule: −4**
99	90	**81**	72	**63**	**54**	**Rule: −9**
110	130	**150**	170	**190**	**210**	**Rule: +20**
107	97	**87**	**77**	67	**57**	**Rule: −10**
36	42	**48**	54	**60**	**66**	**Rule: +6**
24	36	48	**60**	**72**	**84**	**Rule: +12**
235	233	**231**	229	**227**	**225**	**Rule: −2**

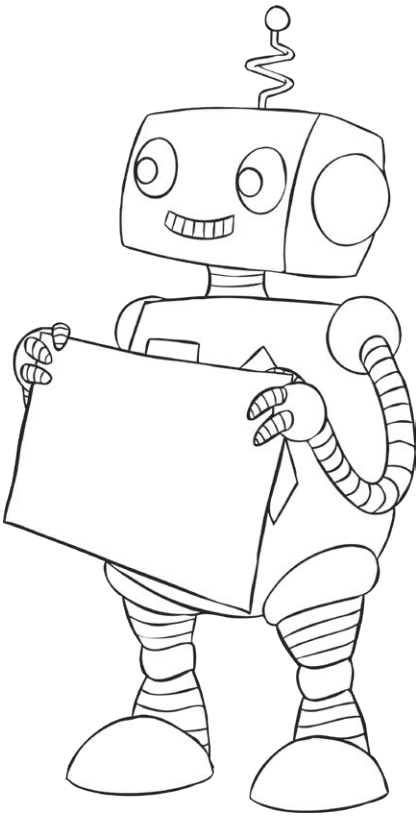

Identifying Number Pattern Rules

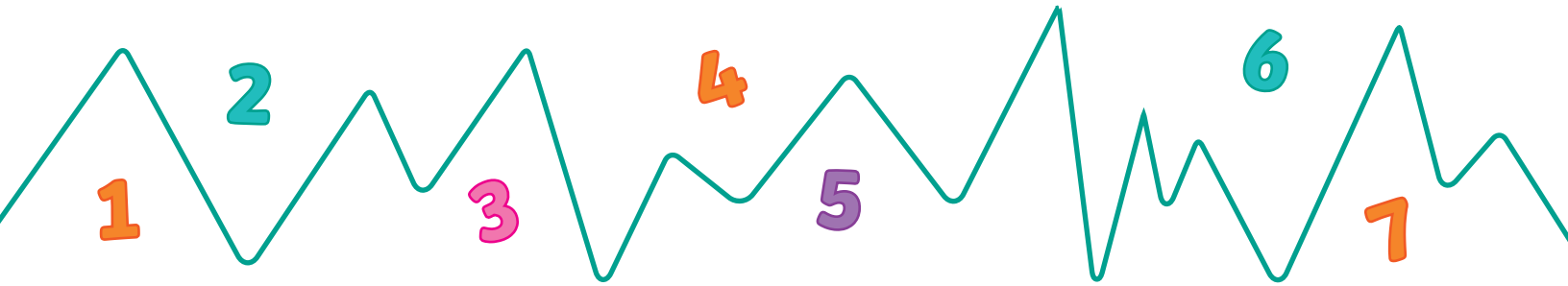

Work out what the number pattern rule is for each of these patterns. The pattern might be increasing (addition +) or decreasing (subtraction −).

Use the rule to help you complete the number patterns.

30	____	60	75	____	____	**Rule:** _____
66	63	____	____	____	51	**Rule:** _____
249	244	____	____	229	____	**Rule:** _____
21	28	____	____	49	____	**Rule:** _____
72	60	48	____	____	____	**Rule:** _____
8	16	24	____	____	____	**Rule:** _____
132	____	140	____	148	____	**Rule:** _____
109	100	____	____	73	____	**Rule:** _____

visit twinkl.com

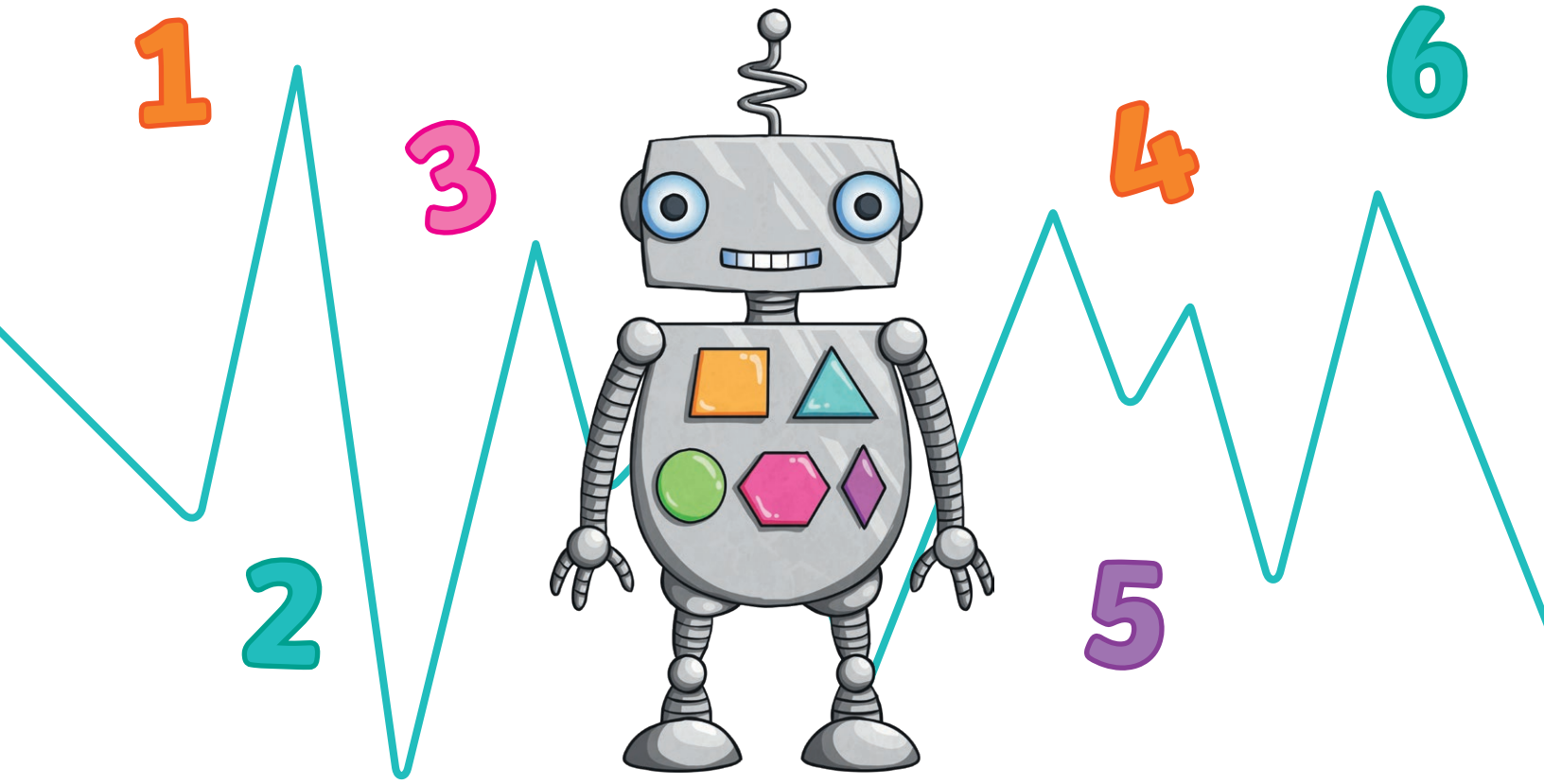

Can you create your own tricky addition and subtraction number patterns?

Don't forget to write down the rule!

My addition number pattern rule: _____

My number pattern is: ___ ___ ___ ___ ___ ___

My subtraction number pattern rule: _____

My number pattern is: ___ ___ ___ ___ ___ ___

visit twinkl.com

Identifying Number Pattern Rules **Answers**

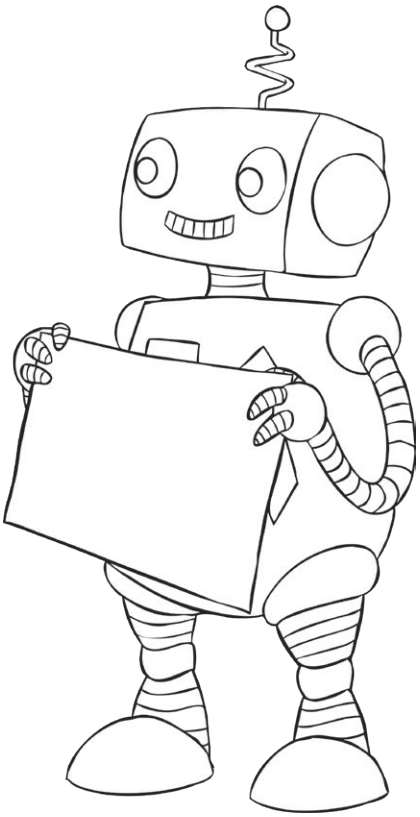

30	**45**	60	75	**90**	**105**	**Rule: +15**
66	63	**60**	**57**	**54**	51	**Rule: −3**
249	244	**239**	**234**	229	**224**	**Rule: −5**
21	28	**35**	**42**	49	**56**	**Rule: +7**
72	60	48	**36**	**24**	**12**	**Rule: −12**
8	16	24	**32**	**40**	**48**	**Rule: +8**
132	**136**	140	**144**	148	**152**	**Rule: +4**
109	100	**91**	**82**	73	**64**	**Rule: −9**